White Rose Maths

Year 4 - Autumn - Block 4

Multiplication & Division

Always, Sometimes, Never

If you write a whole number in a place value grid and multiply it by 10, all the digits move one column to the left.

© White Rose Maths 2019

Annie has multiplied a whole number by 10

Her answer is between 440 and 540

What could her original calculation be?

How many possibilities can you find?

© White Rose Maths 2019

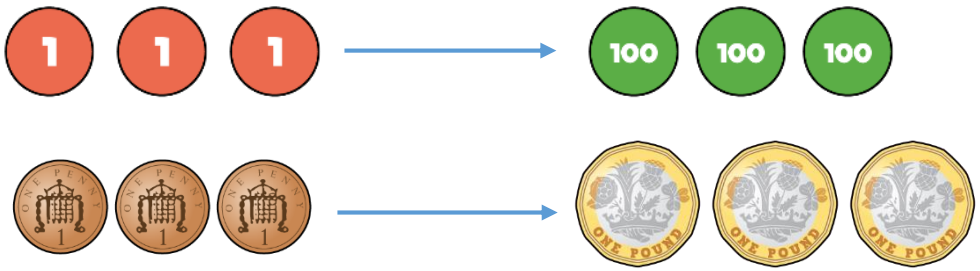

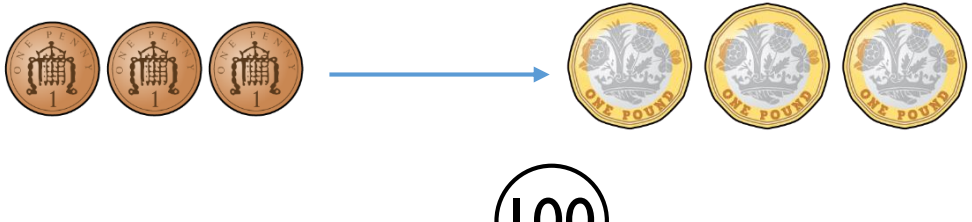

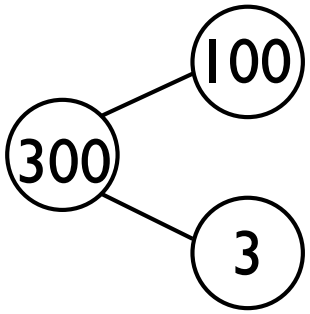

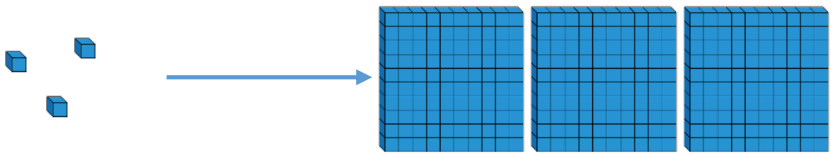

Which representation does **not** show multiplying by 100? Explain your answer.

© White Rose Maths 2019

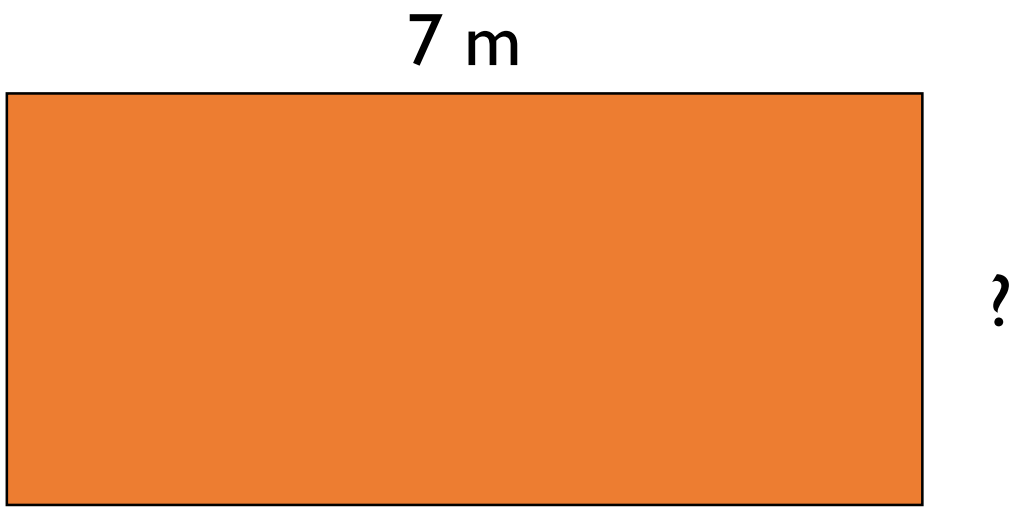

The perimeter of the rectangle is 26 m.

Find the length of the missing side.

Give your answer in cm.

© White Rose Maths 2019

Four children are in a race. The numbers on their vests are:

350	35
3,500	53

Use the clues to match each vest number to a child.

- Jack's number is ten times smaller than Mo's.
- Alex's number is not ten times smaller than Jack's or Dora's or Mo's.
- Dora's number is ten times smaller than Jack's.

© White Rose Maths 2019