MASS - PROBLEMS

GET READY

White Rose Maths

1) If $5 + 3 = 8$, then $8 - 3 = \ ?$

2) Which is greater?

$4 + 4$ or $4 + 5$

3) How do you spell 3?

4)

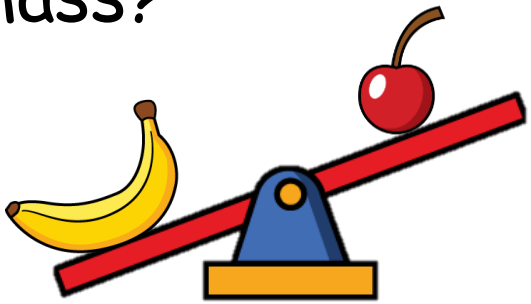

Which has the greater mass?

1) If $5 + 3 = 8$, then $8 - 3 = ?$ 5

2) Which is greater?

$4 + 4$ or $4 + 5$

3) How do you spell 3? three

4)

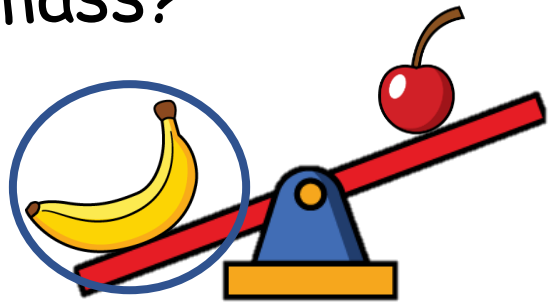

Which has the greater mass?

LET'S LEARN

Measure mass

Have a think

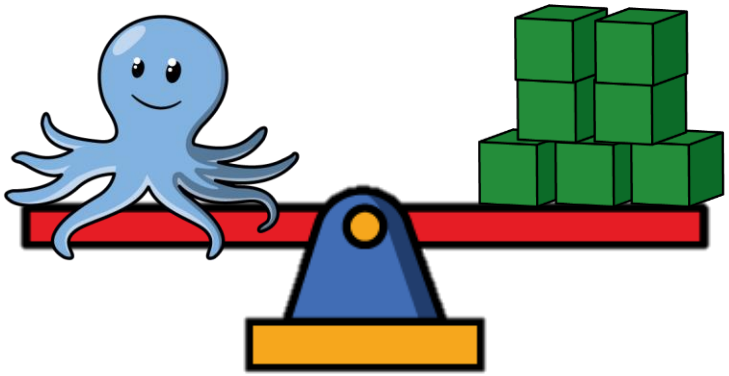

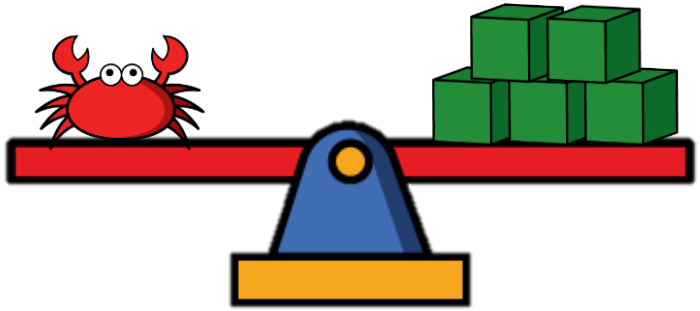

The 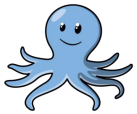 has a mass of 7 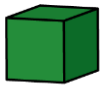

The 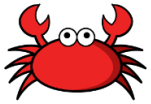 has a mass of 5 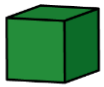

How much heavier is the 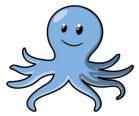 ? 2 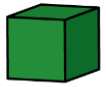

Measure mass

Have a think

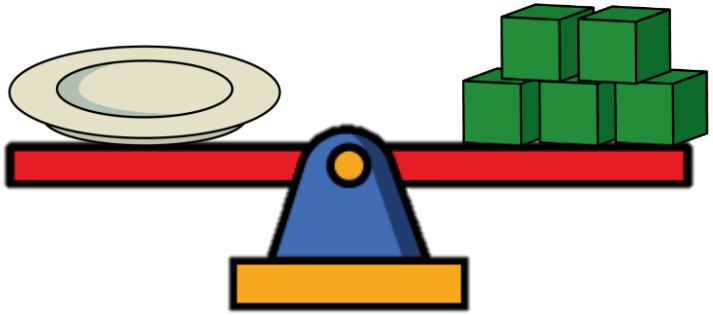

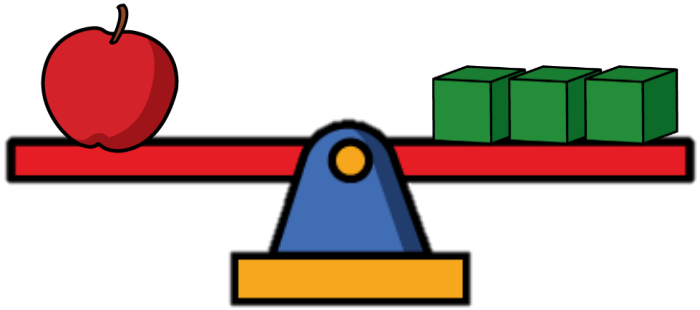

The 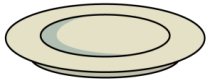 has a mass of 5 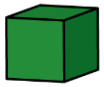

The 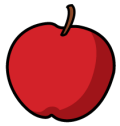 has a mass of 3 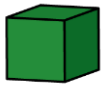

Have a think

The 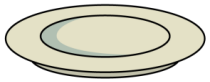 has a mass of 5 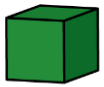

The 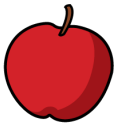 has a mass of 3 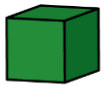

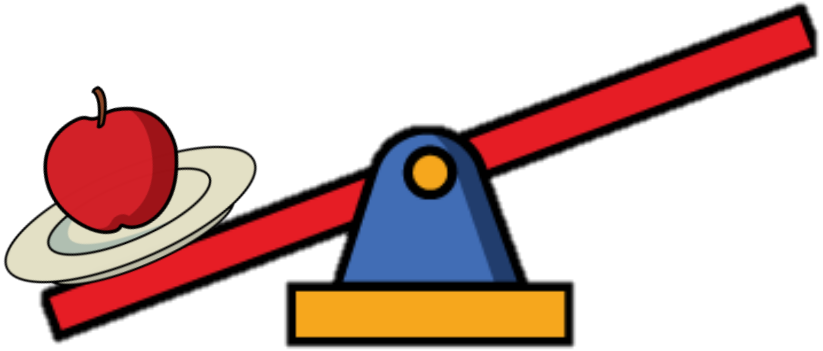

How many blocks are needed to balance the scale? 8

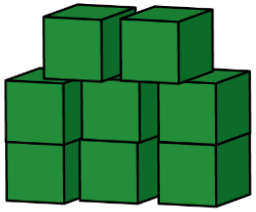

YOUR TURN

Have a go at question 1 on the worksheet

Have a think

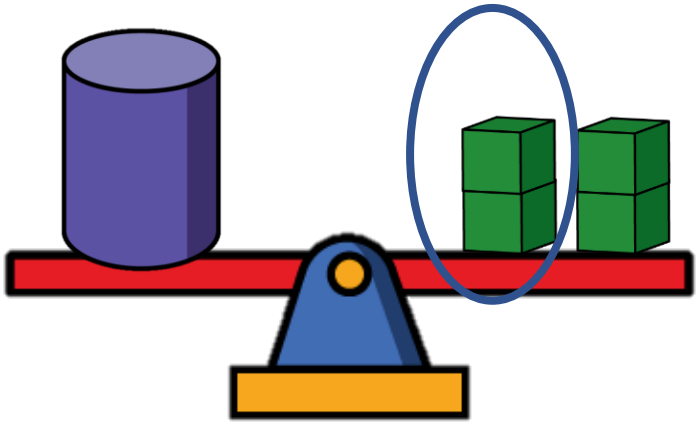

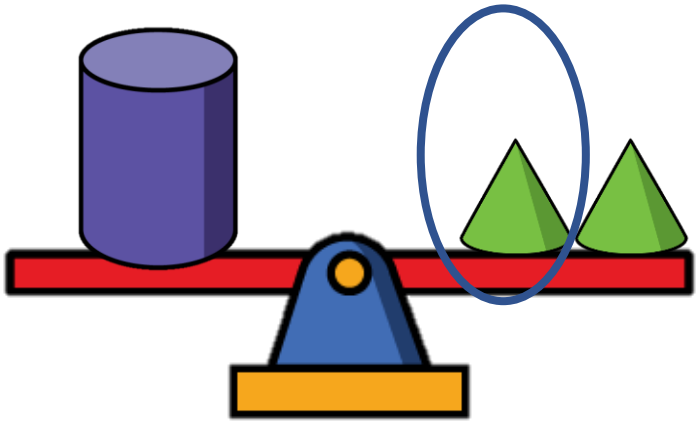

What is the mass of a 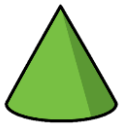 ?

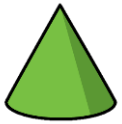 = 2 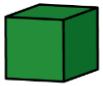

Have a think

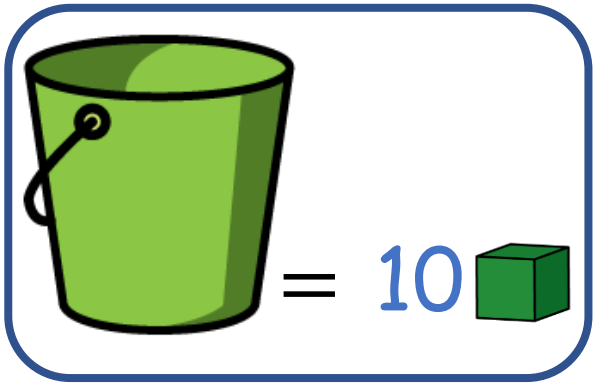

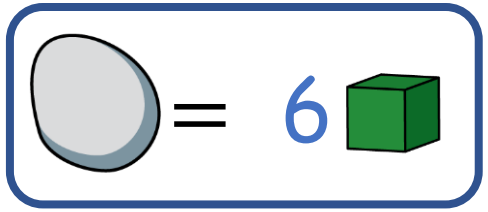

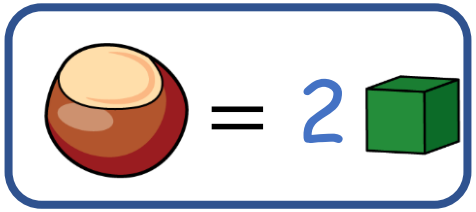

What is the mass of 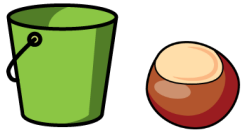 ? 12

What is the mass of 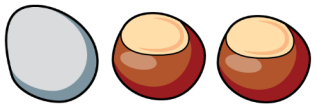 ? 10

Have a think

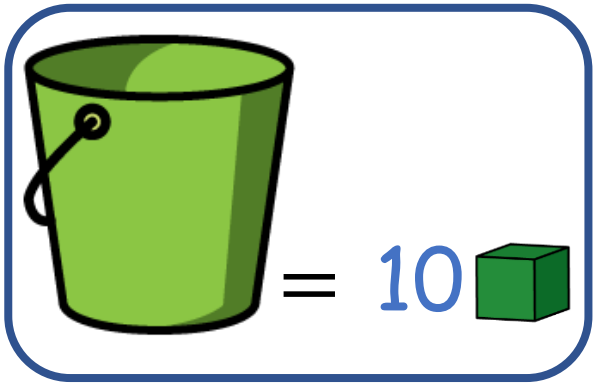

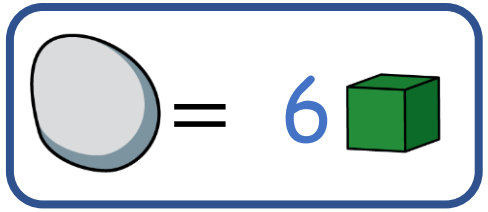

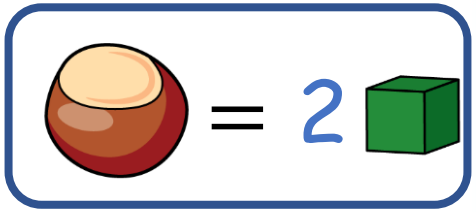

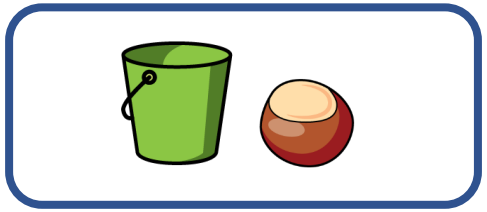

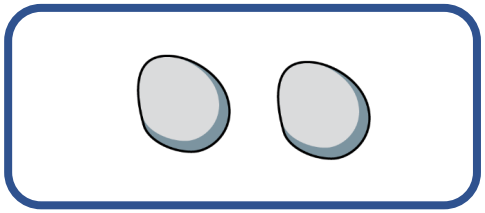

What could make mass of 12 ?

YOUR TURN

Have a go at questions 2 and 3 on the worksheet

Have a think

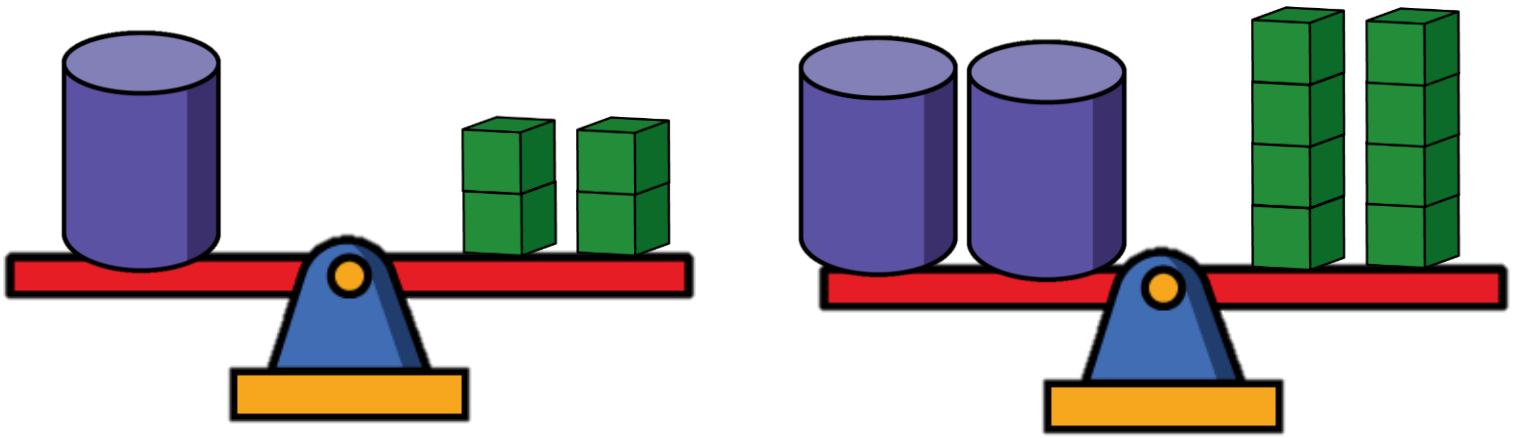

What is the mass of 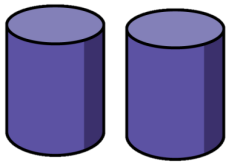 ?

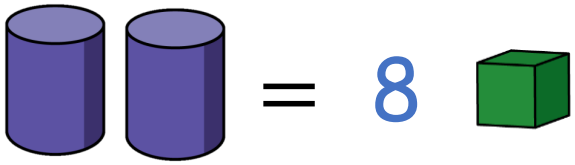 = 8

YOUR TURN

Have a go at question 4 on the worksheet