Maths

Addition and Subtraction

Need a coherently planned sequence of lessons to complement this resource?

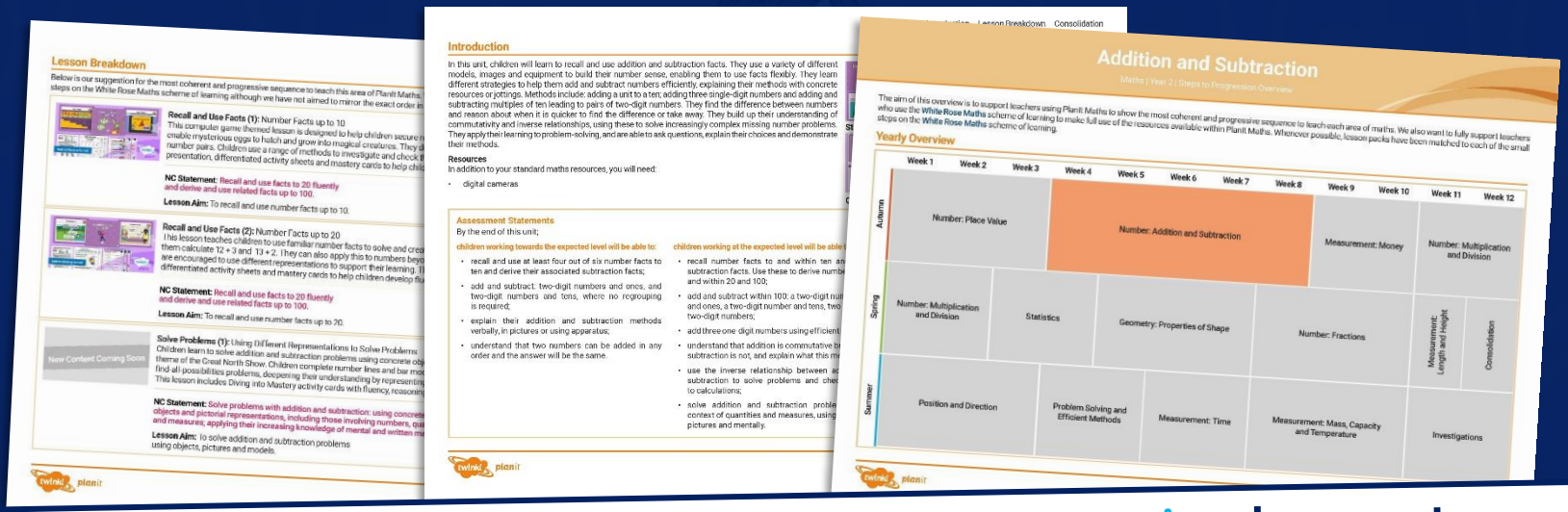

See our Addition and Subtraction Steps to Progression document.

Twinkl PlanIt is our award-winning scheme of work with over 4000 resources.

twinkl planit

twinkl Quality Standard Approved

Choosing Subtraction Strategies

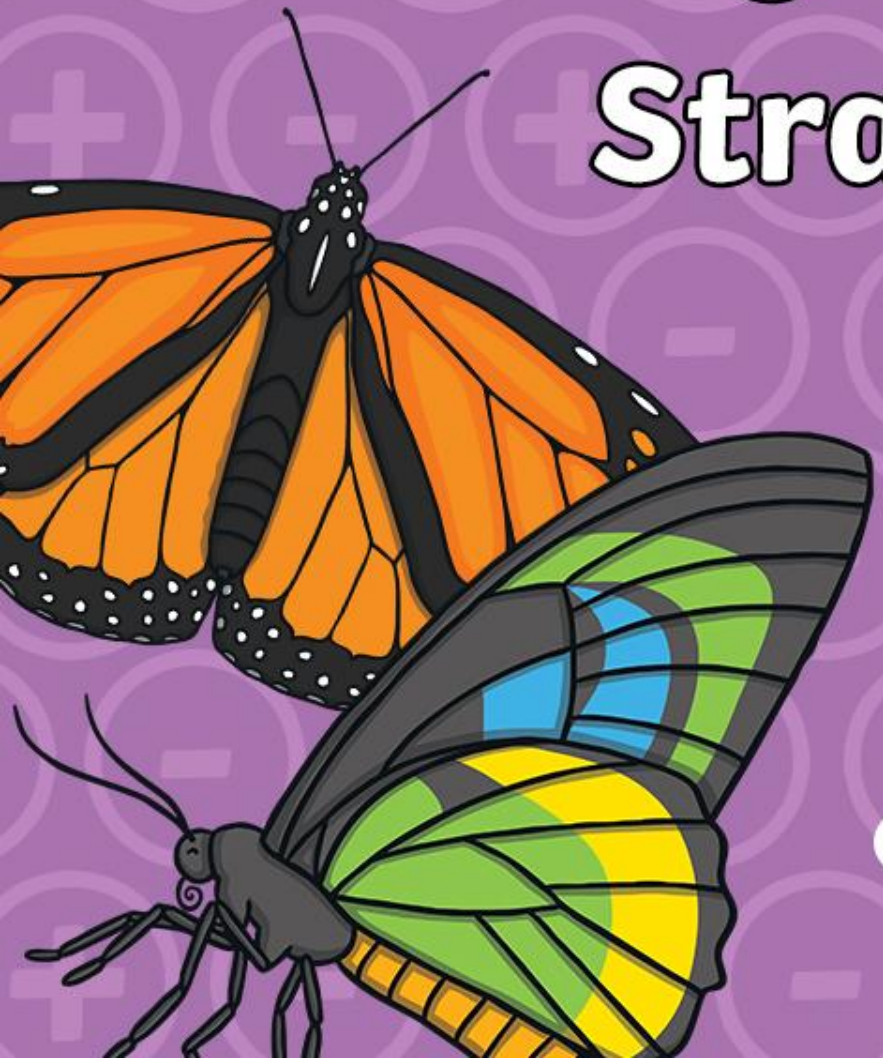

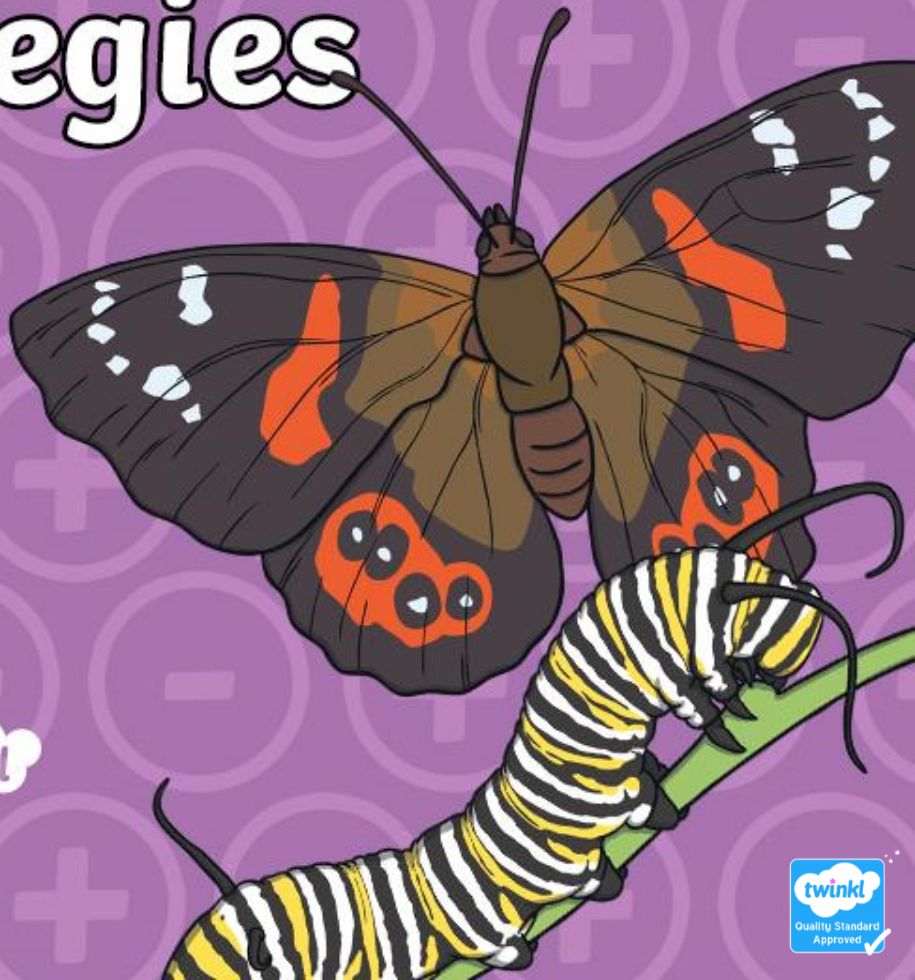

twinkl

twinkl Quality Standard Approved

Aim

- To choose effective subtraction strategies.

Success Criteria

- I can use known number facts to subtract.
- I can count steps between numbers to find the difference.
- I can subtract using a number line.

twinkl.com

Remember It

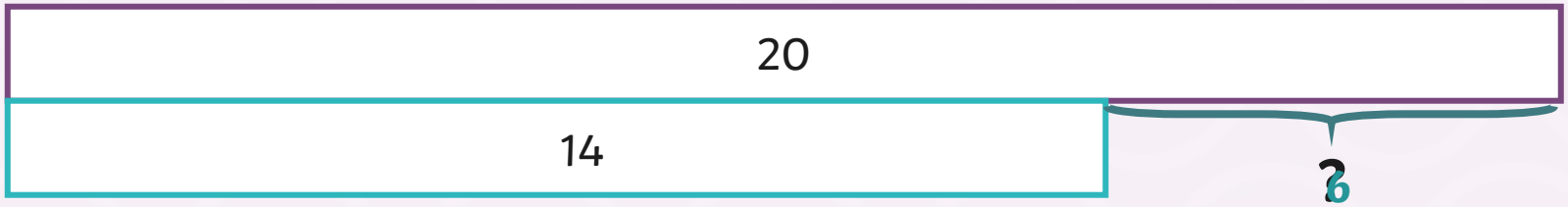

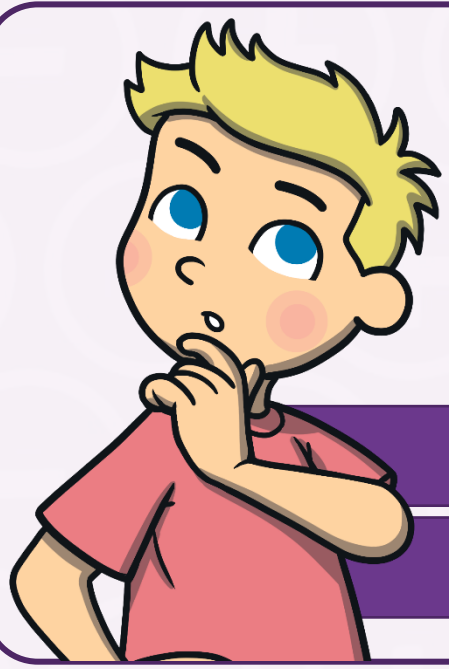

What does this bar model show us about the difference between 14 and 20?

Can you complete the calculations to show the difference between 20 and 14?

14 + 6 = 20

20 – 14 = 6

What is the same about these calculations?

What is different?

twinkl.com

Remember It

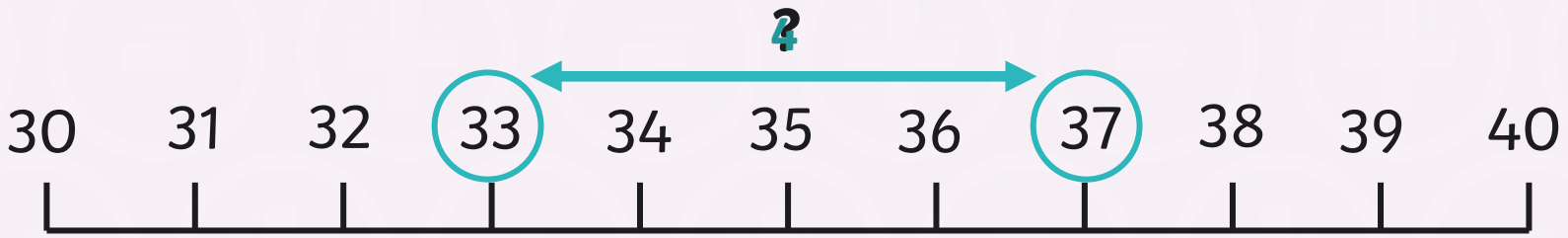

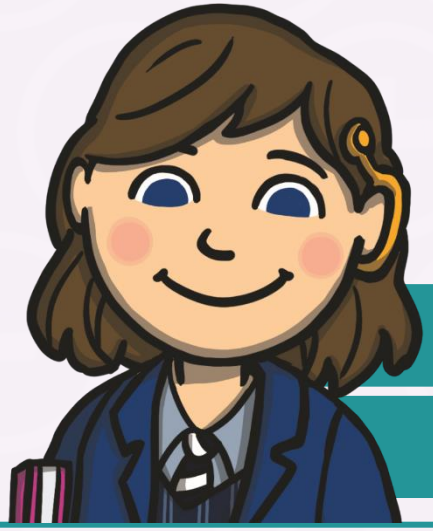

What does this number line show us about the difference between 33 and 37?

Can you complete the calculations to show the difference between 37 and 33?

33 + 4 = 37

37 – 33 = 4

What is the same about these calculations?

What is different?

twinkl.com

Remember It

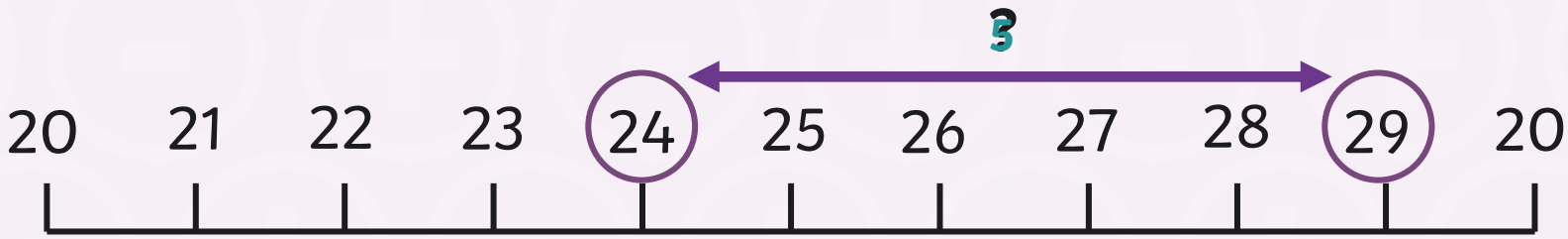

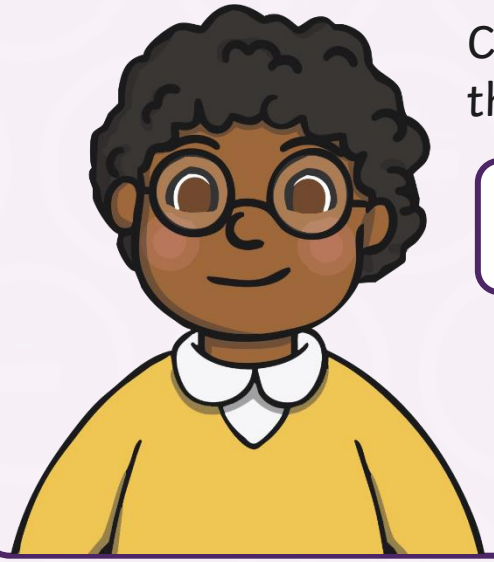

Can you use a number line to find the difference between 24 and 29?

Can you complete the calculations to show the difference between 29 and 24?

24 + 5 = 29

29 – 24 = 5

twinkl.com

The Butterfly House

Whole Class

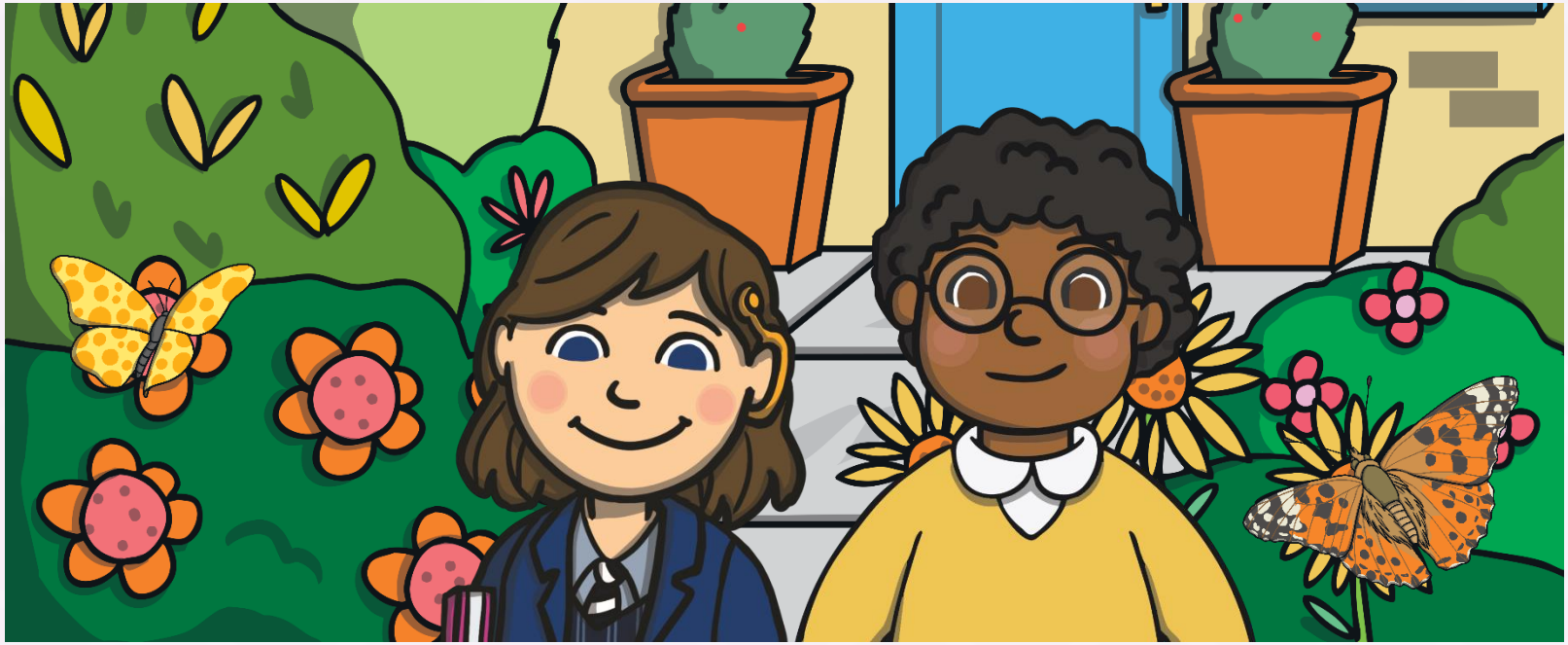

Class 2 are at the Butterfly House.

There are lots of insects to see.

twinkl.com

The Butterfly House

Whole Class

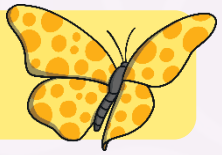

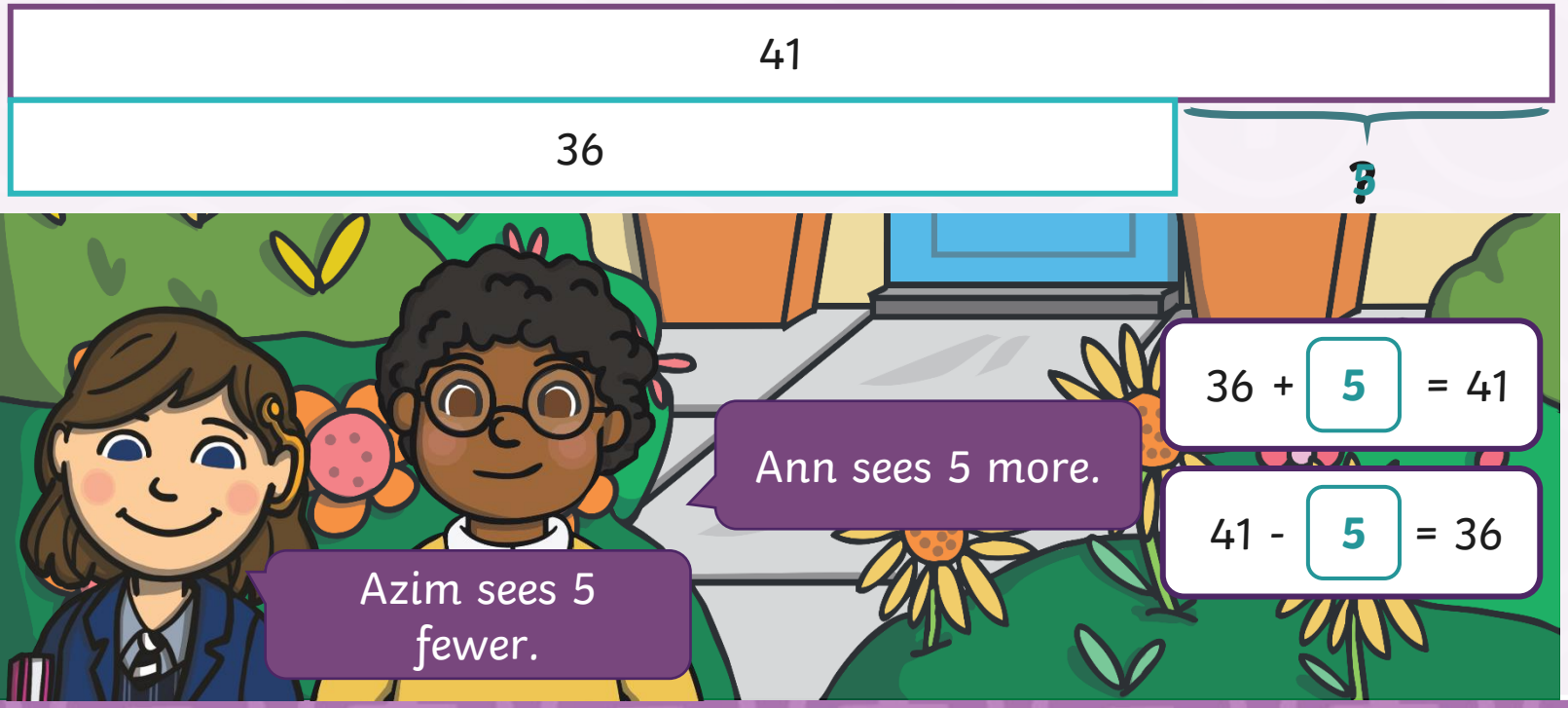

Ann counts 41 butterflies. Azim counts 36.

How many fewer butterflies does Azim see than Ann?

twinkl.com

The Butterfly House

Whole Class

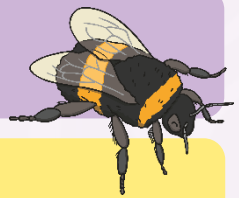

Samira counts 17 bees. Adam counts 3.

How many more bees does Samira see than Adam?

17 –

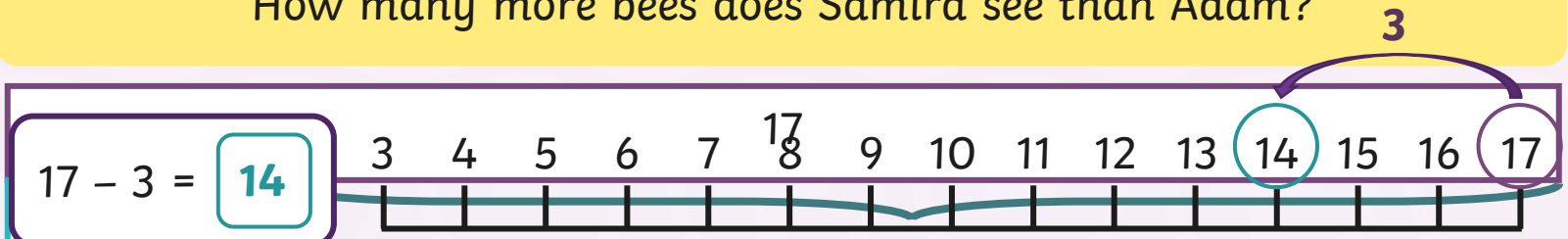

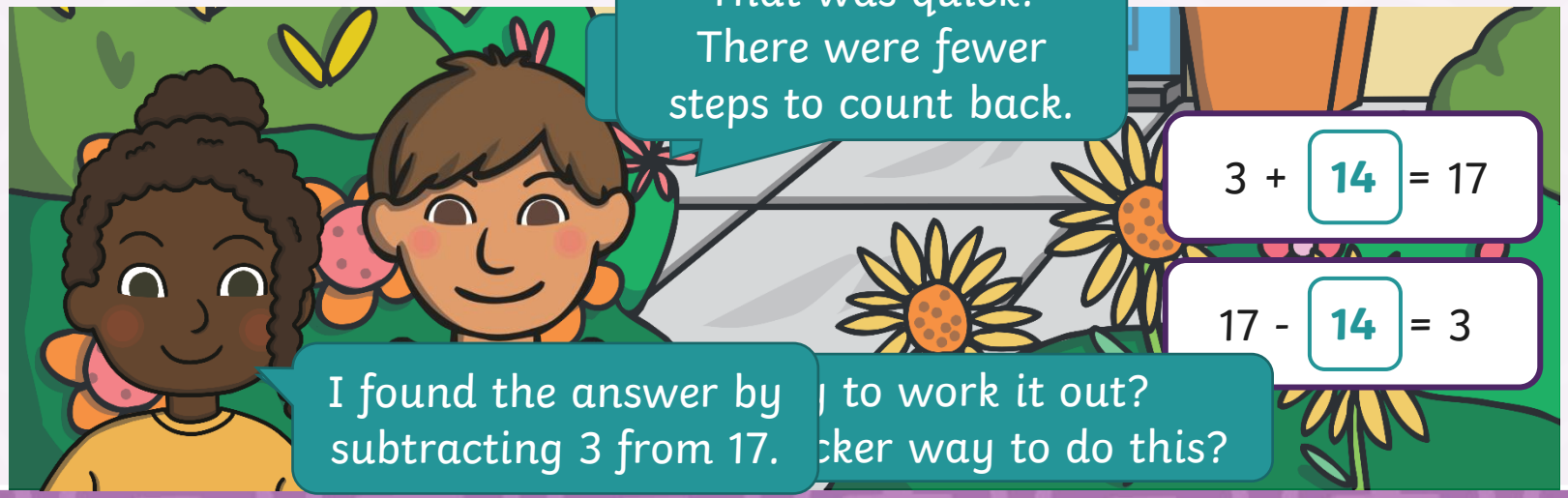

3 = **14**

3 + **14** = 17

17 - **14** = 3

twinkl.com

The Butterfly House

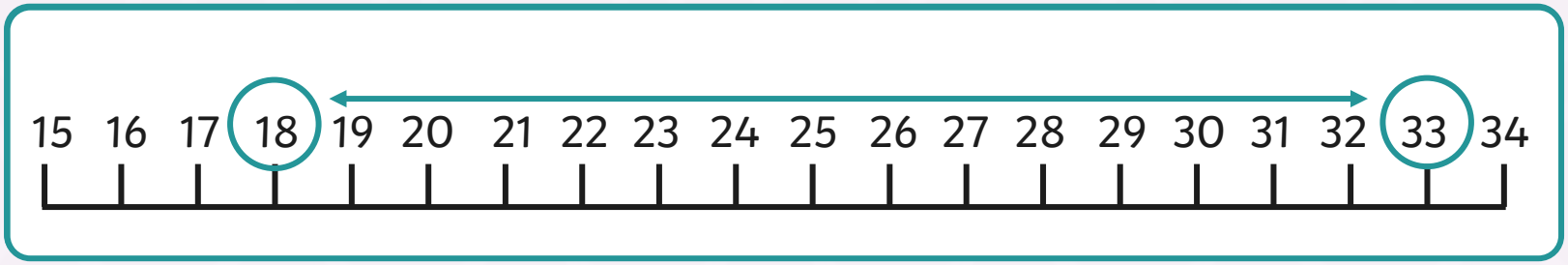

If the gap between the two numbers is greater, try a different strategy.

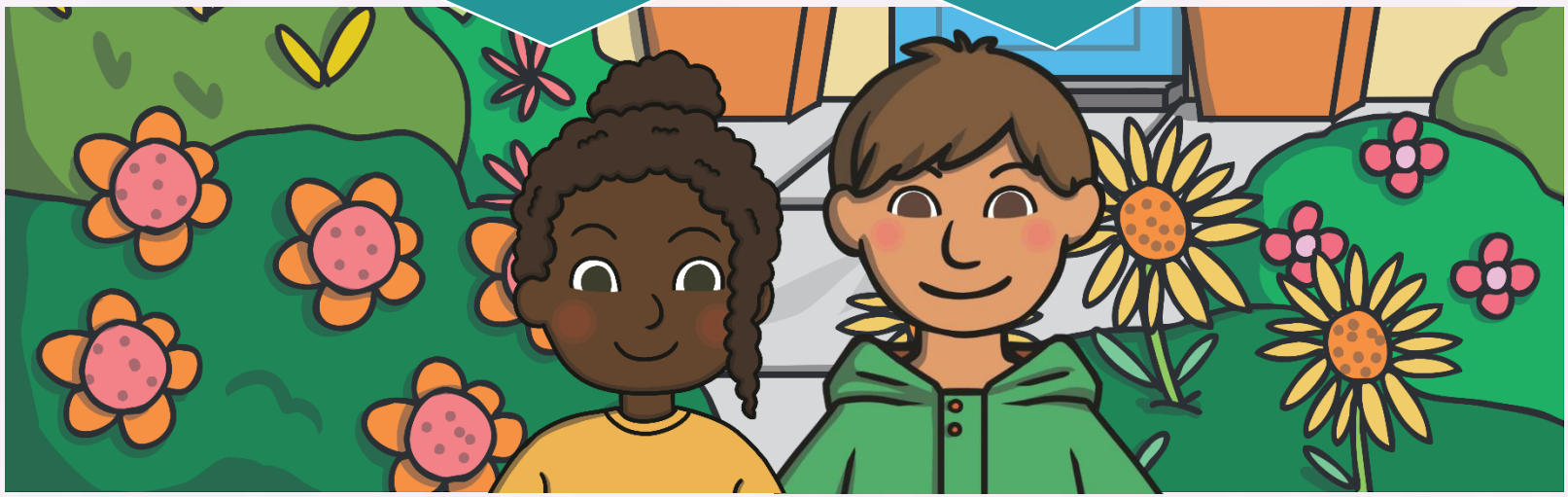

twinkl.com

Strategies

Whole Class

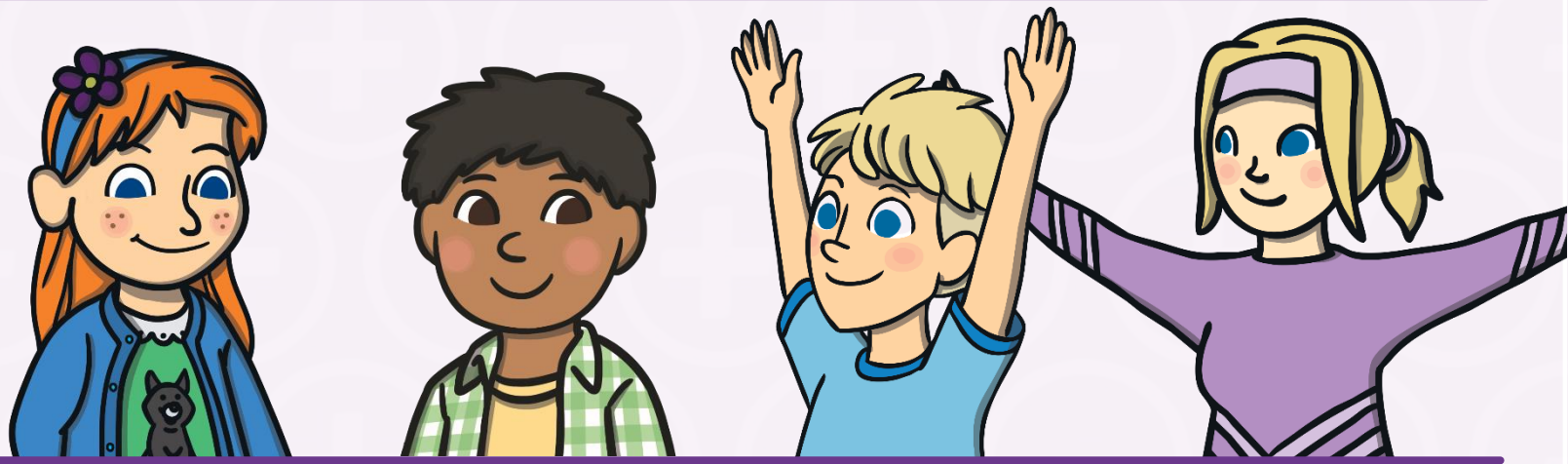

We know lots of strategies to help us solve subtraction calculations.

Let's remind ourselves of some of the strategies that we have learnt so we know what will help us solve different calculations.

twinkl.com

Strategies

Whole Class

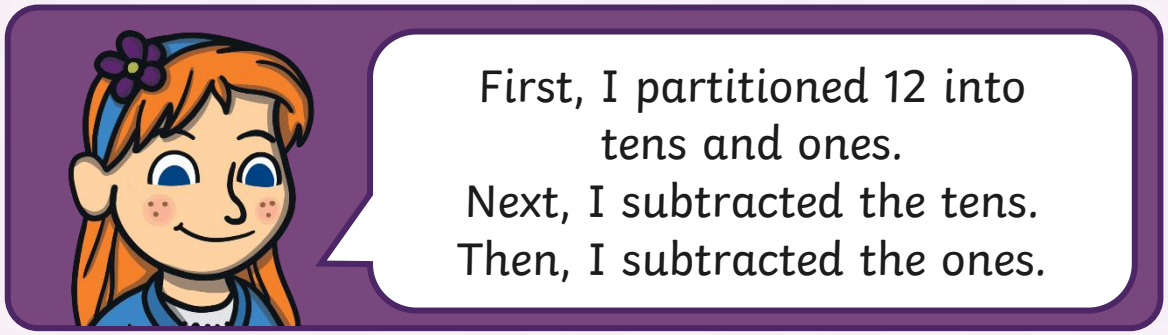

Subtract a 2-digit number from a 2-digit number not crossing ten.

38 – 12 = **26**

10 **2**

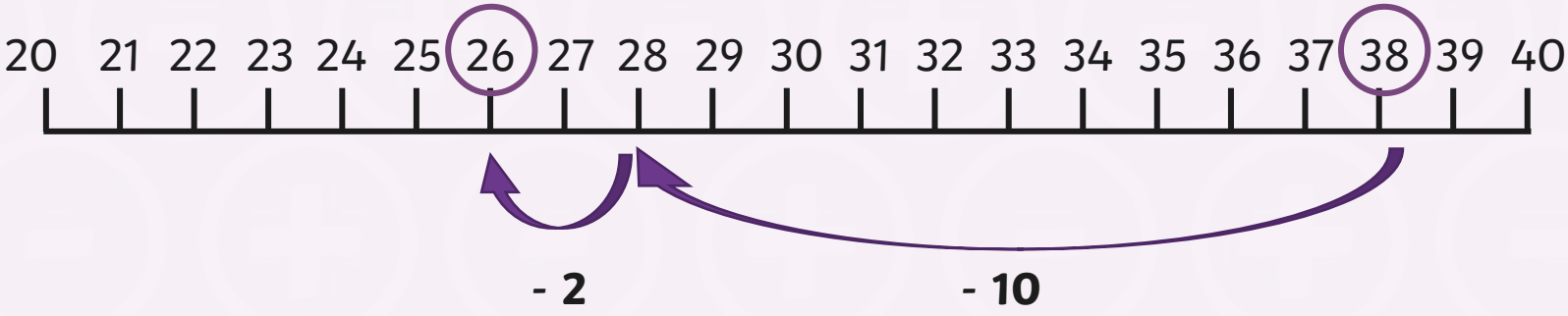

twinkl.com

Strategies

Whole Class

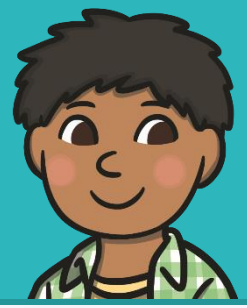

Subtract a 2-digit number from a 2-digit number not crossing ten.

First, I partitioned 12 into tens and ones.
Next, I subtracted the ones.
Then, I subtracted the tens.

38 – 12 = **26**

10 **2**

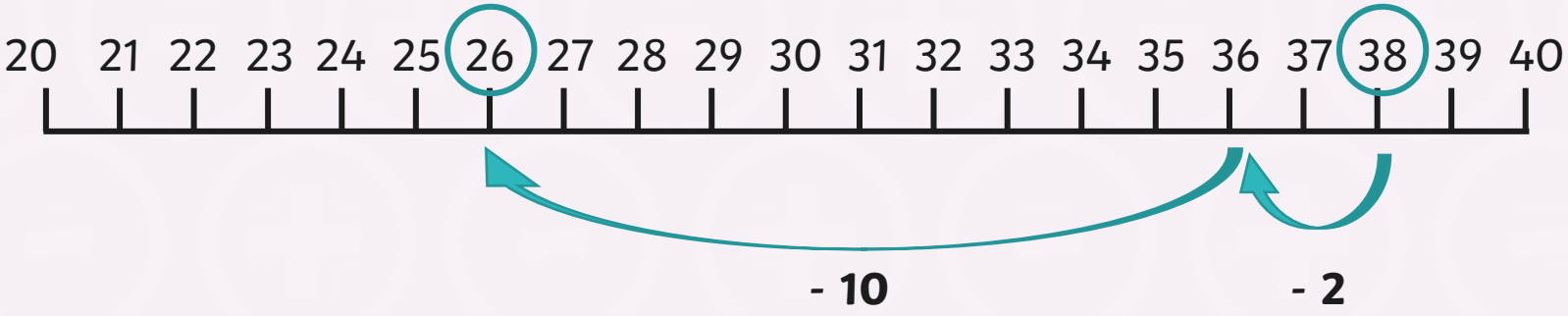

twinkl.com

Strategies

Whole Class

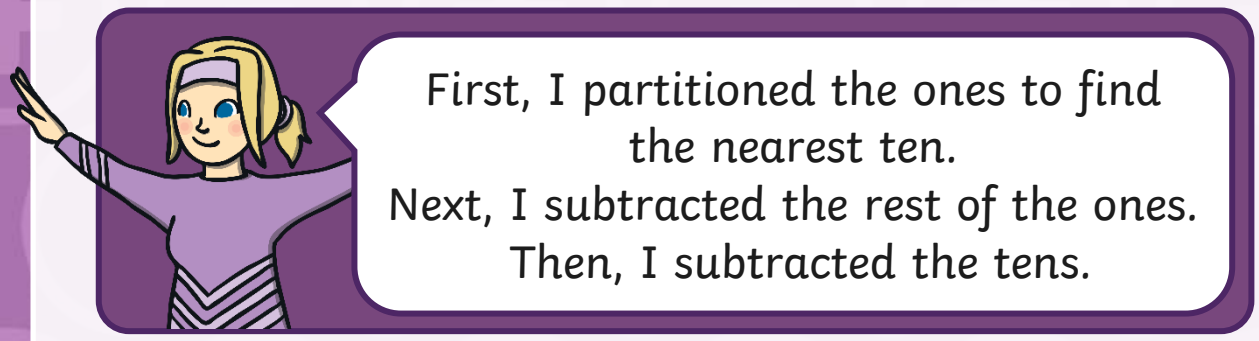

Subtract a 2-digit number from a 2-digit number crossing ten.

46 –

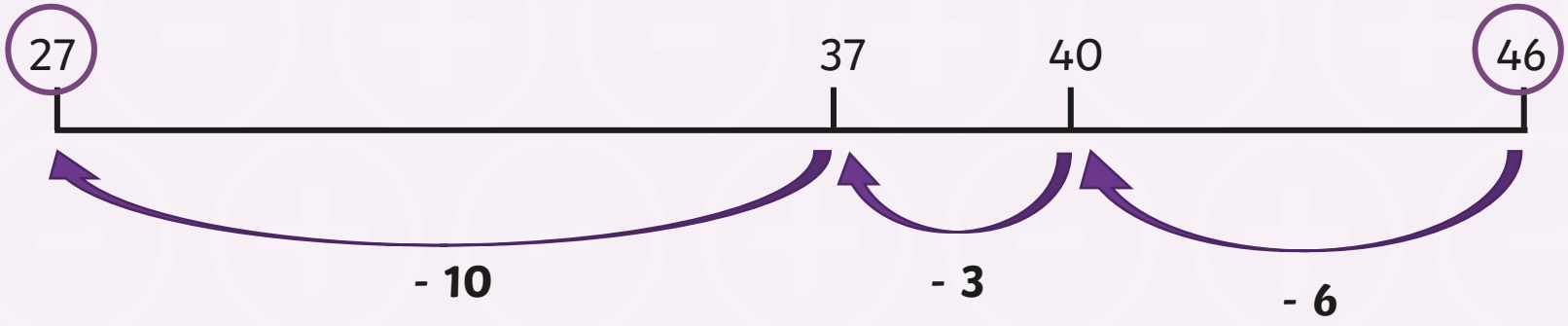

19 = **27**

6 3

twinkl.com

Strategies

Whole Class

Subtract a 2-digit number from a 2-digit number crossing ten.

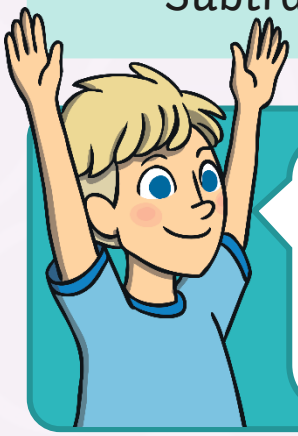

First, I subtracted the tens.
Next, I partitioned the ones to find the nearest ten.
Then, I subtracted the rest of the ones.

46 – 19 = **27**

6 **3**

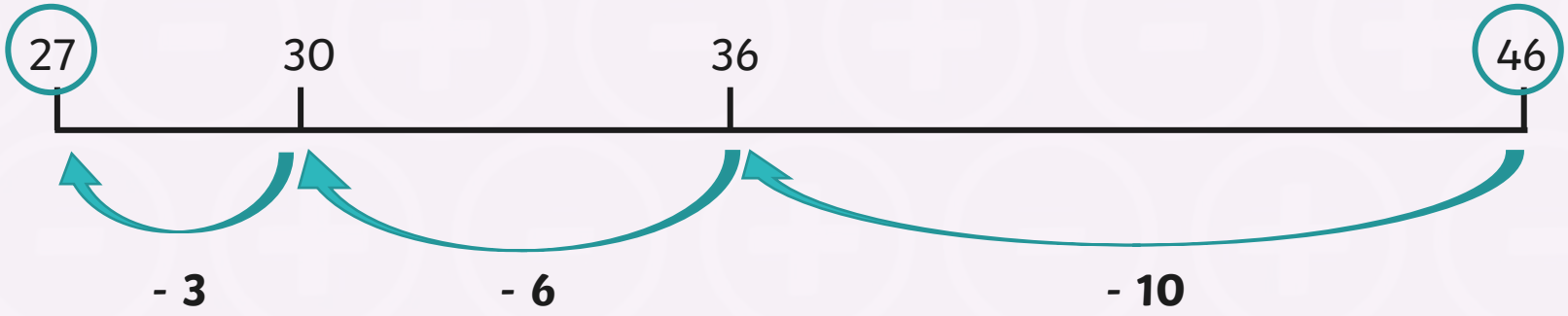

twinkl.com

Problem-Solving

Work with a partner.

Which strategy will you use to solve this problem?

There were 23 blue butterflies and 18 red butterflies.
How many more blue butterflies were there than red?

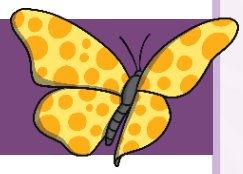

$$18 + \boxed{5} = 23$$

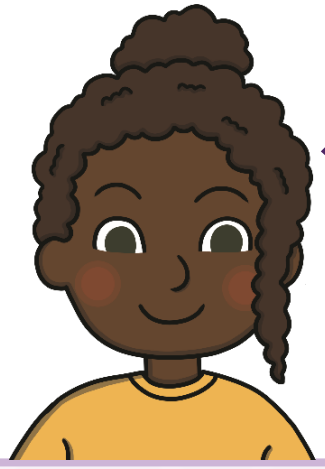

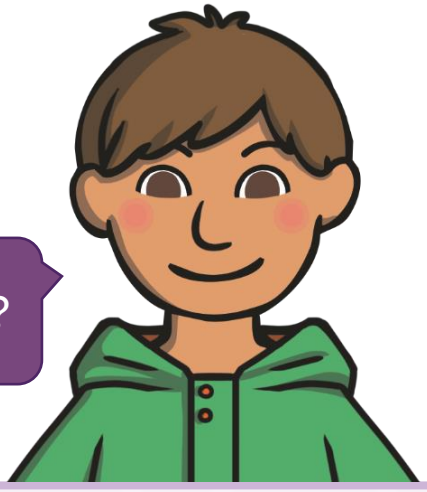

What did you do?

Can you explain why?

twinkl.com

Problem-Solving

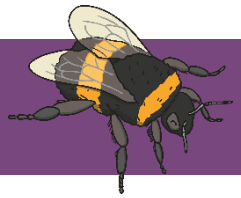

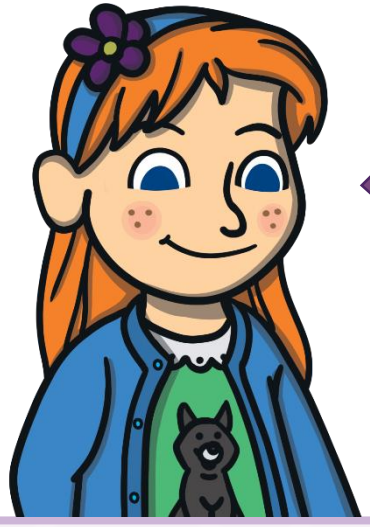

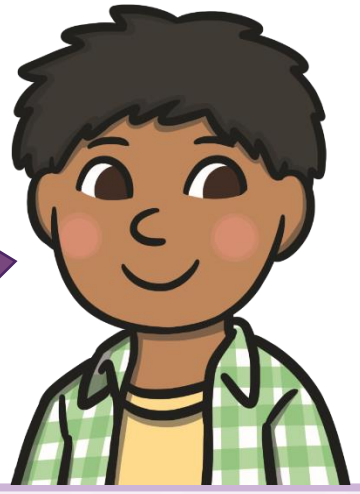

Work with a partner.

How will you solve this problem?

There were 47 bees and 21 ladybirds.
How many fewer ladybirds were there?

47 - **26** = 21

Did you find your answer quickly?

Would a different strategy be more efficient?

twinkl.com

Problem-Solving

Work with a partner.

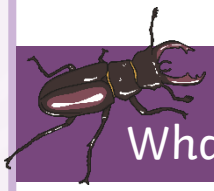

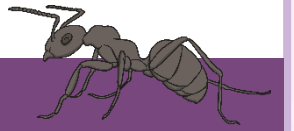

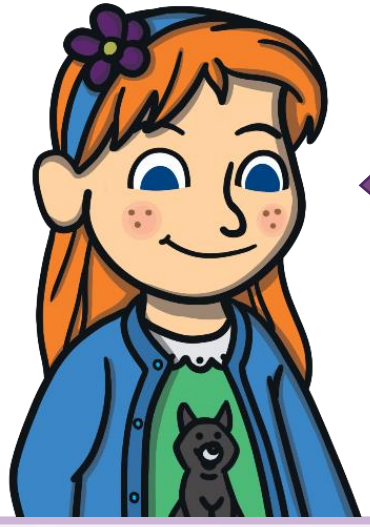

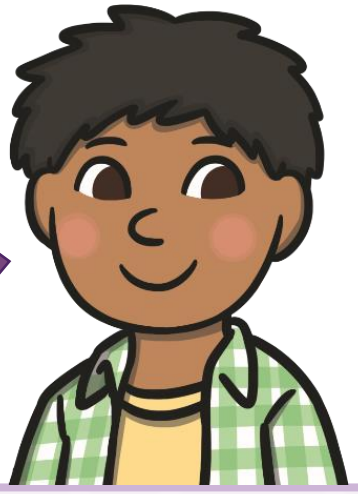

Which strategy will help you to solve this problem?

There were 31 ants and 17 beetles.
What was the difference between the number of ants and beetles?

31 - **14** = 17

Did your strategy work well for you?

Should you try a different way?

twinkl.com

Choosing Subtraction Strategies

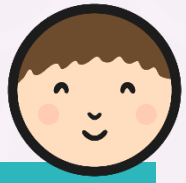

Choosing Subtraction Strategies

To choose effective subtraction strategies.

We saw lots of butterflies. 16 orange. 23 pink.

How many fewer orange butterflies did we see?

23 - ☐ = 16

I saw 12 ladybirds. I saw 37 ants.

What was the difference?

37 - ☐ = 12

There are 42 caterpillars and 28 beetles.
How many more caterpillars are there?

42 - ☐ = 28

£19 £23 £34 £45

Choose two gifts. What is the difference between the prices?

The difference between ☐ and ☐ is £ ☐.

The difference between ☐ and ☐ is £ ☐.

twinkl planit ★ Maths | Year 2 | Addition and Subtraction: Difference | Lesson 2 of 2: Choosing Subtraction Strategies visit twinkl.com

ng Subtraction Strategies

traction strategies.

lots of butterflies. 37 orange. 44 pink.

How many fewer orange butterflies did we see?

44 - ☐ = 37

5 ladybirds. I saw 59 ants.

What was the difference?

59 - ☐ = 35

There are 63 caterpillars and 26 beetles.
How many more caterpillars are there?

63 - ☐ = 26

gifts. What is the difference between the prices?

£32 £45 £53

difference between ☐ and ☐ is £ ☐.

difference between ☐ and ☐ is £ ☐.

difference between ☐ and ☐ is £ ☐.

Maths | Year 2 | Addition and Subtraction: Difference | Lesson 2 of 2: Choosing Subtraction Strategies visit twinkl.com

Subtraction Strategies

strategies.

butterflies. 65 orange. 48 pink.

any fewer orange butterflies did we see?

65 - ☐ = 48

birds. I saw 53 ants.

What was the difference?

96 - ☐ = 53

re 74 caterpillars and 37 beetles.
any more caterpillars are there?

74 - ☐ = 37

£65 £92

The difference between:

s £ ☐. ☐ and ☐ is £ ☐.

s £ ☐. ☐ and ☐ is £ ☐.

s £ ☐. ☐ and ☐ is £ ☐.

Maths | Year 2 | Addition and Subtraction: Difference | Lesson 2 of 2: Choosing Subtraction Strategies visit twinkl.com

twinkl.com

Diving into Mastery

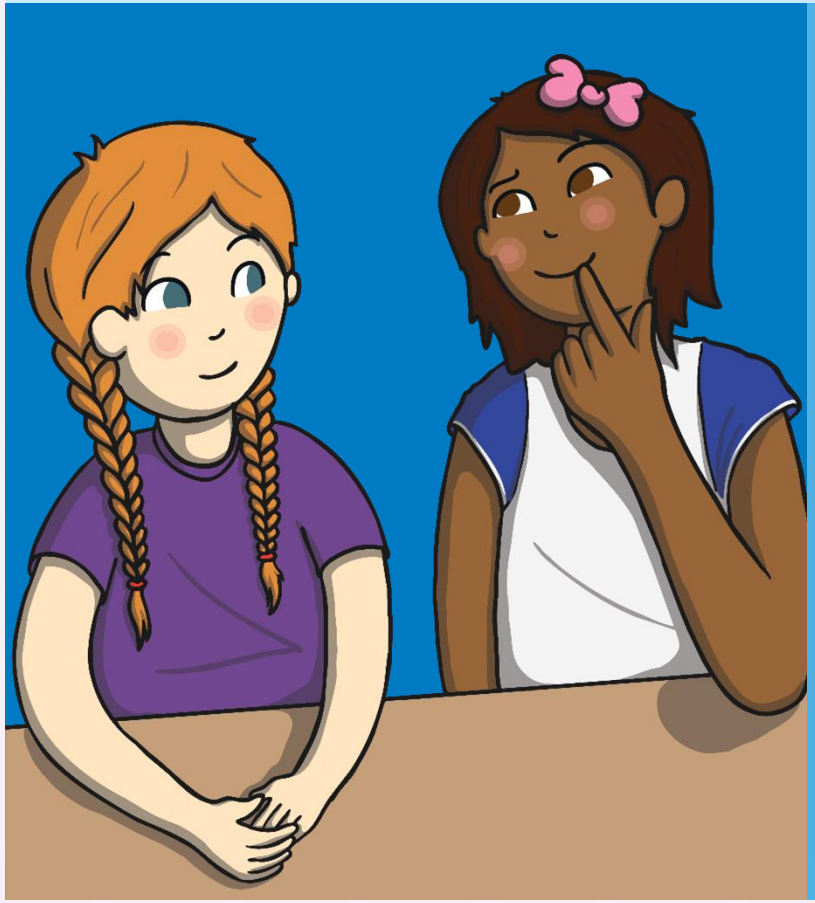

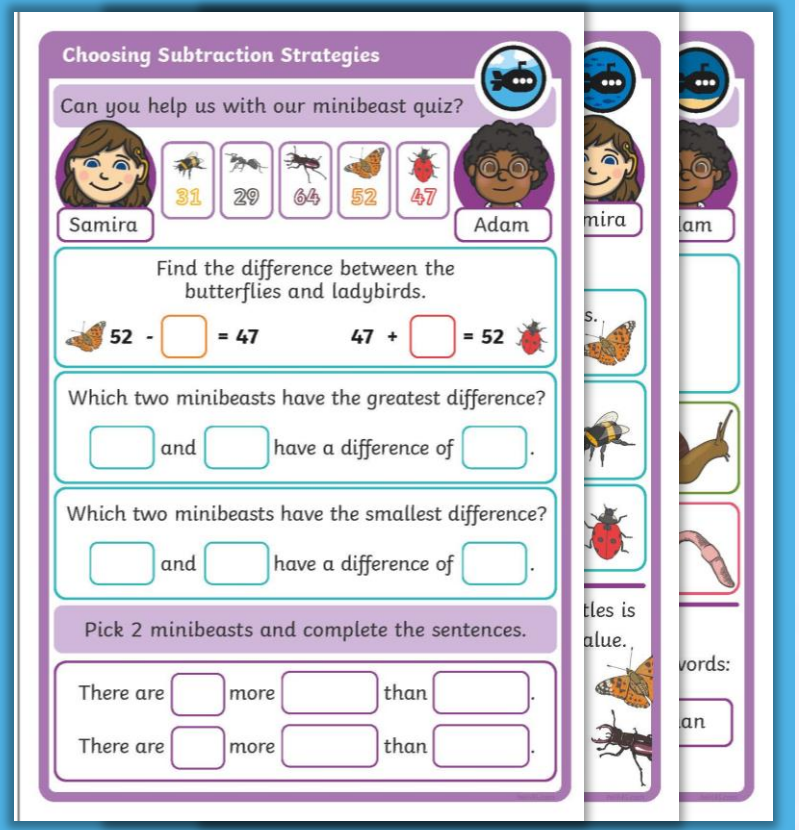

Dive in by completing your own activity!

Choosing Subtraction Strategies

Can you help us with our minibeast quiz?

Samira

31 29 64 52 47

Adam

Find the difference between the butterflies and ladybirds.

52 - ☐ = 47 47 + ☐ = 52

Which two minibeasts have the greatest difference?

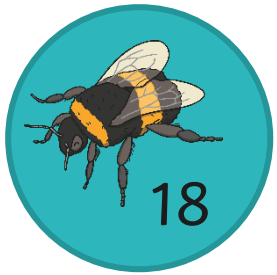

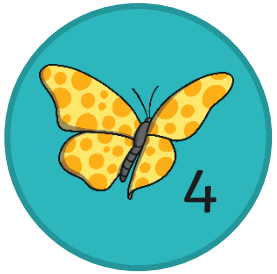

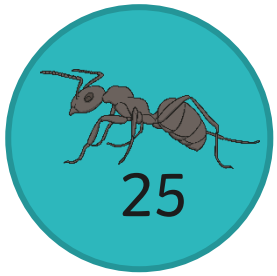

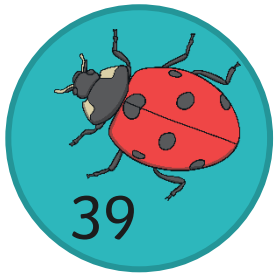

☐ and ☐ have a difference of ☐.

Which two minibeasts have the smallest difference?

☐ and ☐ have a difference of ☐.

Pick 2 minibeasts and complete the sentences.

There are ☐ more ☐ than ☐.

There are ☐ more ☐ than ☐.

twinkl.com

Insects Everywhere

Whole Class

Work with a partner.

Choose 2 numbers.

Use different strategies to find the difference between them.

Which strategy worked best?

Can you explain why?

twinkl.com

Aim

- To choose effective subtraction strategies.

Success Criteria

- I can use known number facts to subtract.
- I can count steps between numbers to find the difference.
- I can subtract using a number line.

twinkl.com

twinkl

twinkl
Quality Standard
Approved