Add across 10

I can add across 10.

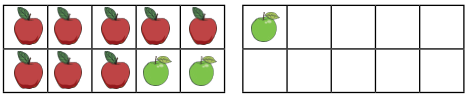

8 + 3 = **11**

2 1

Make ten, then add the ones.

9 + 2 = ☐

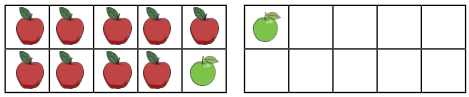

8 + 4 = ☐

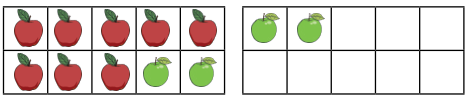

6 + 5 = ☐

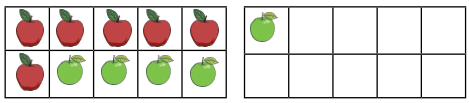

9 + 3 = ☐

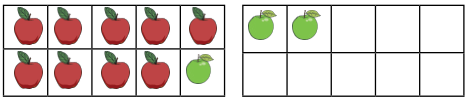

7 + 4 = ☐

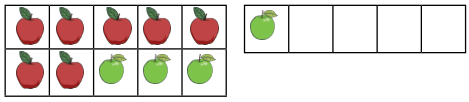

Now add your own green apples, then find the total.

6 + 6 = ☐

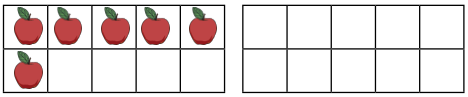

8 + 5 = ☐

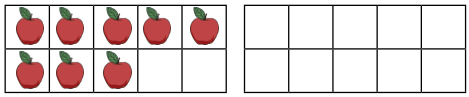

Add across 10 Answers

I can add across 10.

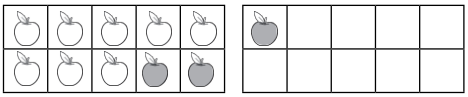

8 + 3 = 11

2 1

Make ten, then add the ones.

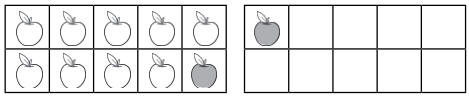

9 + 2 = 11

1 1

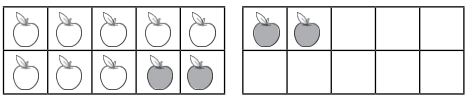

8 + 4 = 12

2 2

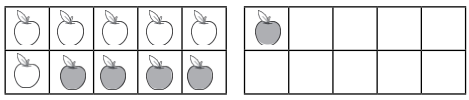

6 + 5 = 11

4 1

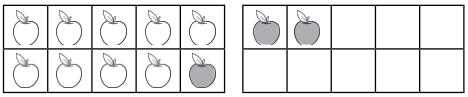

9 + 3 = 12

1 2

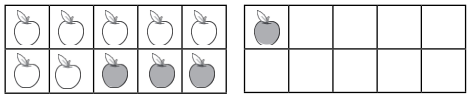

7 + 4 = 11

3 1

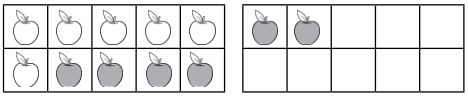

6 + 6 = 12

4 2

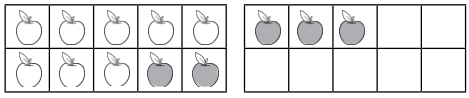

8 + 5 = 13

2 3

Add across 10

I can add across 10.

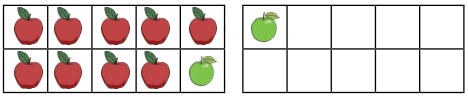

9 + 2 = **11**

1 1

Make ten, then add the ones.

6 + 7 =

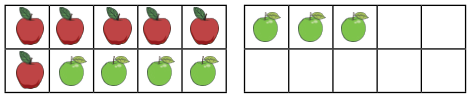

7 + 5 =

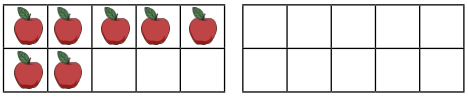

8 + 6 =

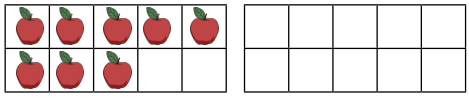

9 + 4 =

7 + 7 =

8 + 8 =

9 + 5 =

Add across 10 Answers

I can add across 10.

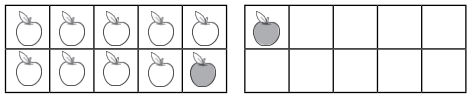

9 + 2 = 11

1 1

Make ten, then add the ones.

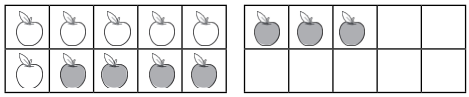

6 + 7 = 13

4 3

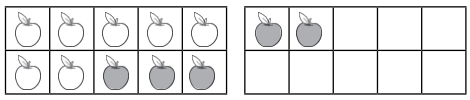

7 + 5 = 12

3 2

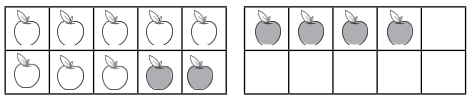

8 + 6 = 14

2 4

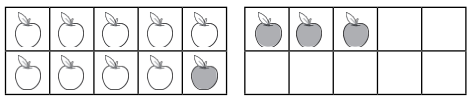

9 + 4 = 13

1 3

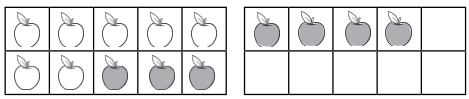

7 + 7 = 14

3 4

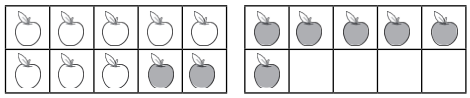

8 + 8 = 16

2 6

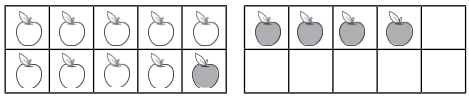

9 + 5 = 14

1 4

Add across 10

I can add across 10.

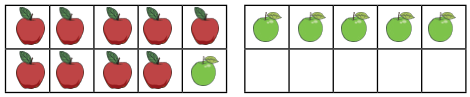

9 + 6 = **15**

1 5

Make ten, then add the ones.

6 + 5 =

7 + 6 =

8 + 7 =

9 + 8 =

6 + 9 =

8 + 8 =

9 + 7 =

Add across 10 Answers

I can add across 10.

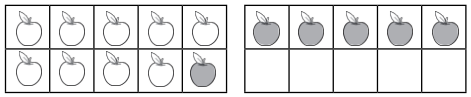

9 + 6 = 15

1 5

Make ten, then add the ones.

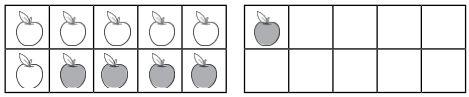

6 + 5 = 11

4 1

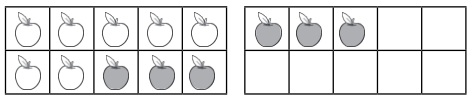

7 + 6 = 13

3 3

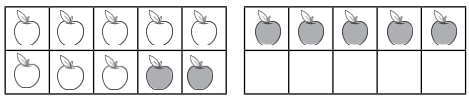

8 + 7 = 15

2 5

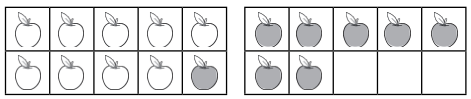

9 + 8 = 17

1 7

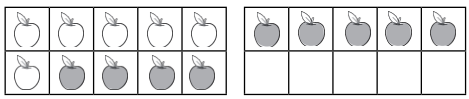

6 + 9 = 15

4 5

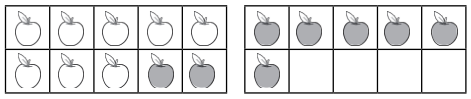

8 + 8 = 16

2 6

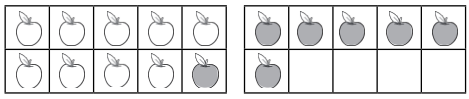

9 + 7 = 16

1 6