Maths

Addition and Subtraction

Need a coherently planned sequence of lessons to complement this resource?

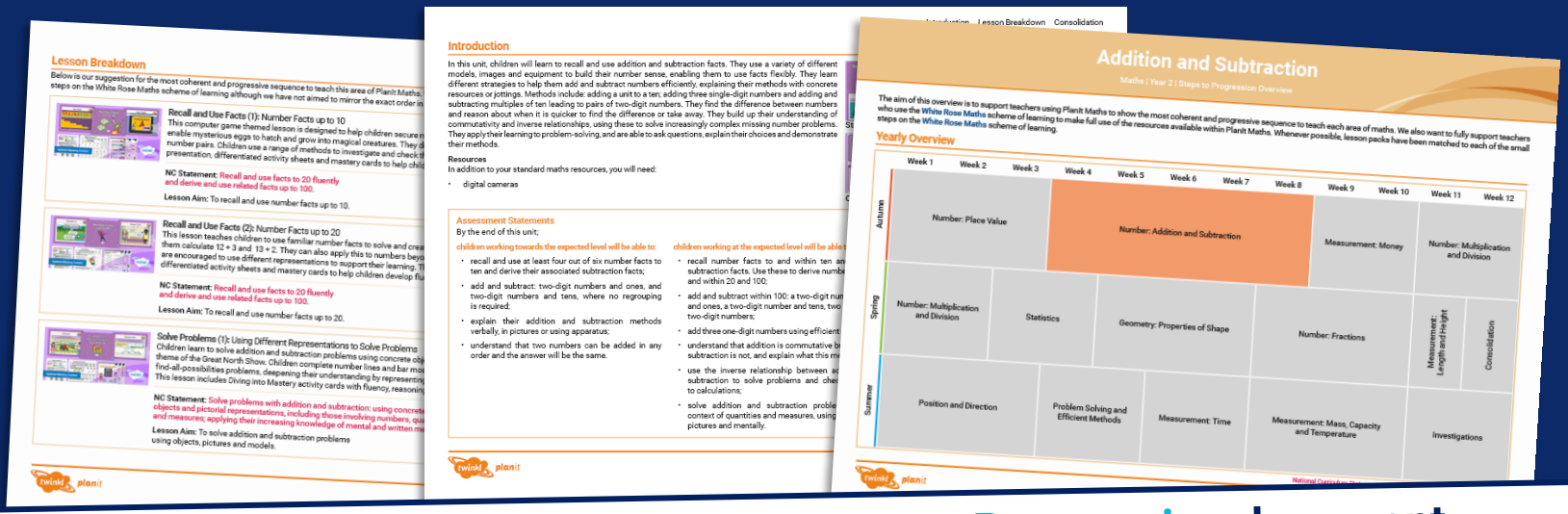

See our Addition and Subtraction Steps to Progression document.

Twinkl PlanIt is our award-winning scheme of work with over 4000 resources.

twinkl planit

twinkl.com

Add and Subtract 9

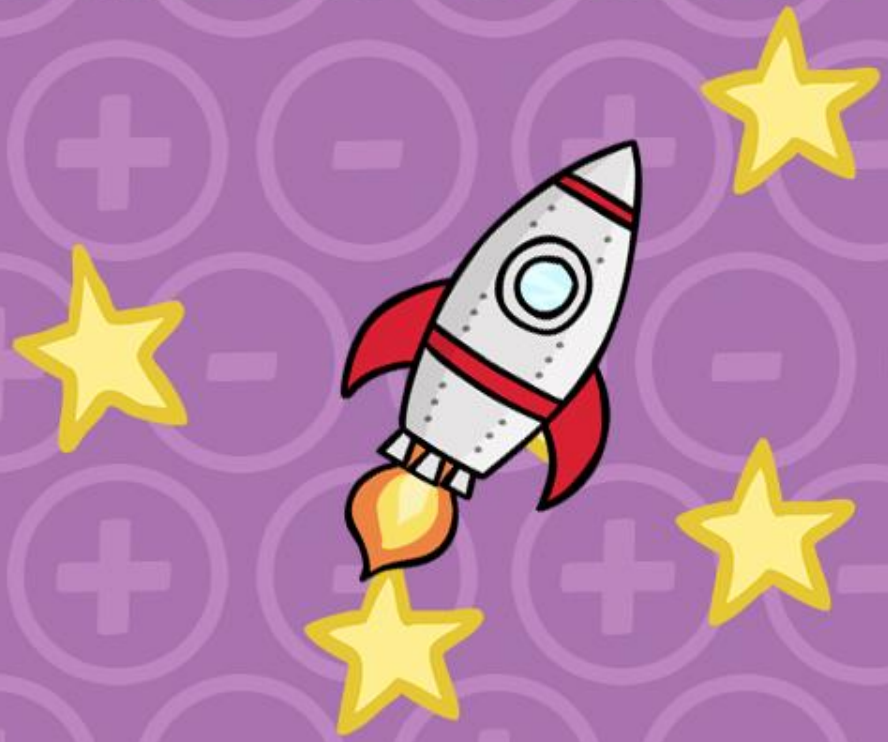

twinkl

twinkl Quality Standard Approved

Aim

- To add and subtract 9 from any 2-digit number.

Success Criteria

- I can add 9.
- I can subtract 9.
- I can spot a pattern.
- I can explain the pattern and use it to help me.

twinkl.com

Remember It

Turn over 2 cards and make a 2-digit number.

Add 10 to your number. Subtract 10 from your number.
Write a calculation each time.
Repeat a few times.

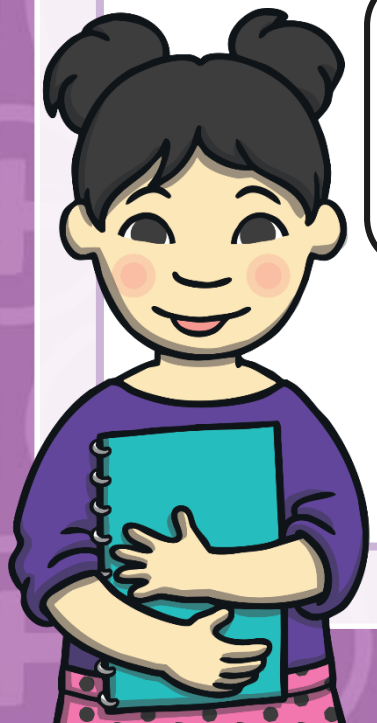

I made 74.

7	4

74 + 10 = 84

74 – 10 = 64

twinkl.com

Remember It

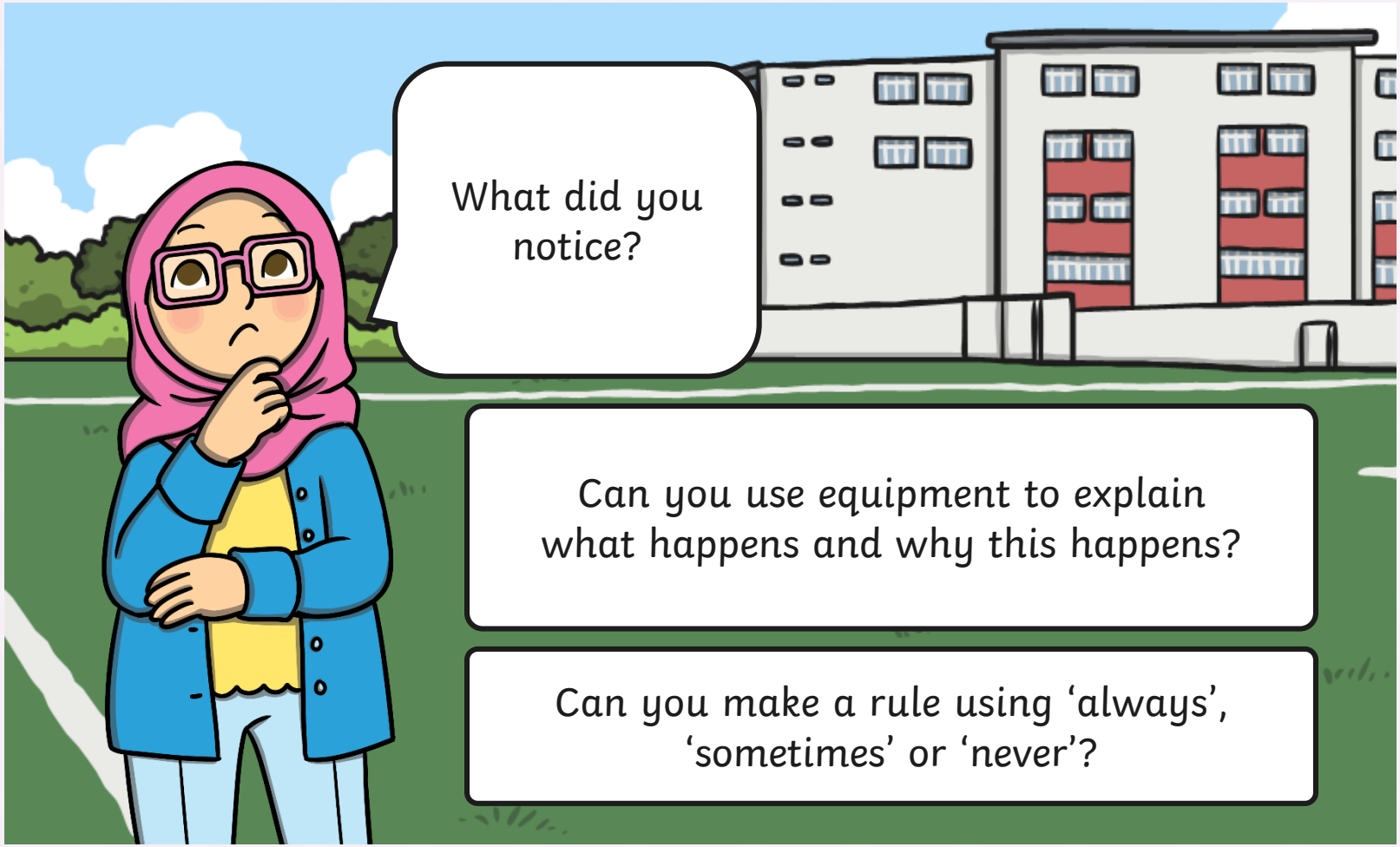

Can you use equipment to explain what happens and why this happens?

Can you make a rule using ‘always’, ‘sometimes’ or ‘never’?

twinkl.com

Adding Ten

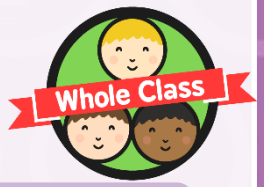

21 + 10 = **31**

Tens	Ones
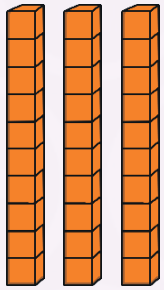 3	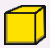 1

What happened to the tens column? What happened to the ones column? Why did this happen?

twinkl.com

Adding Nine

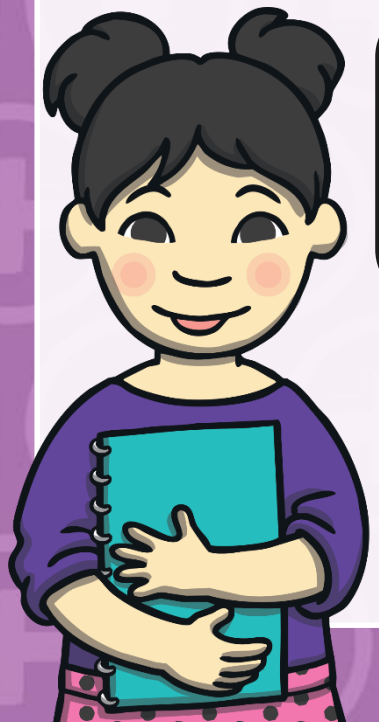

Whole Class

What do you think will happen when we add 9?

Compare 9 to 10.

What do you notice?

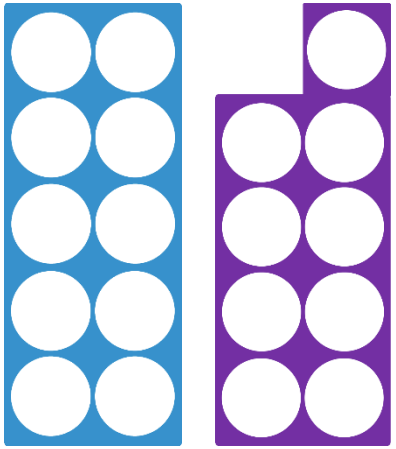

I can see that 9 is one less than 10, but how will that help me add 9?

twinkl.com

Adding Nine

Whole Class

I need to add 9 so first I add 10.

23 + 9 = **32**

9 is one less than 10 so now I need to take 1 away.

Tens	Ones
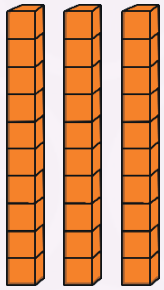	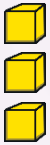
3	3

What happened in the tens column? What happened in the ones column? Why did this happen?

twinkl.com

Adding Nine

Whole Class

I need to add 9 so first I add 10.

35 + 9 = **44**

9 is one less than 10 so now I need to take 1 away.

Tens	Ones
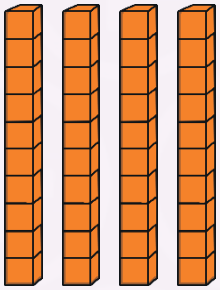	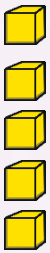
4	5

What happened in the tens column? What happened in the ones column? Why did this happen?

twinkl.com

Practise

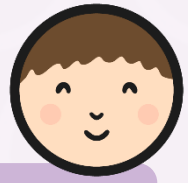

Choose a colour and complete each calculation.

24 + 9 =	33	22 + 9 =	31	9 + 9 =	18
34 + 9 =	43	23 + 9 =	32	18 + 9 =	27
44 + 9 =	53	24 + 9 =	33	27 + 9 =	36
54 + 9 =	63	25 + 9 =	34	36 + 9 =	45
64 + 9 =	73	26 + 9 =	35	45 + 9 =	54

What did you notice? Why does this happen?

twinkl.com

Subtracting Ten

Whole Class

40 – 10 = **30**

Tens	Ones
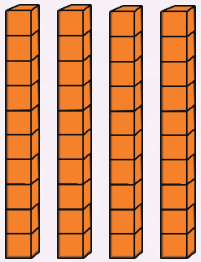 4	0

What happened to the tens column? What happened to the ones column? Why did this happen?

twinkl.com

Subtracting Nine

Whole Class

I need to subtract 9 so first I subtract 10.

45 – 9 = **36**

I have taken away 1 too many so now I need to add one back on.

Tens	Ones
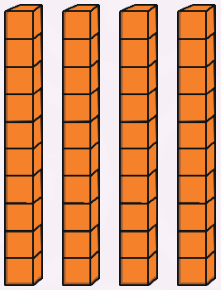	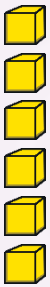
4	6

What happened in the tens column? What happened in the ones column? Why did this happen?

twinkl.com

Subtracting Nine

Whole Class

I need to subtract 9 so first I subtract 10.

74 – 9 = **65**

I have taken away 1 too many so now I need to add one back on.

Tens	Ones
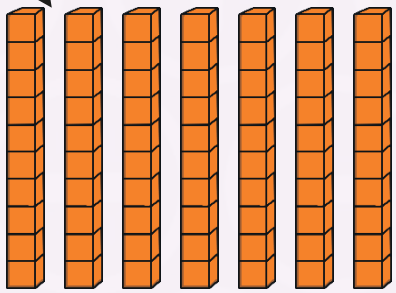	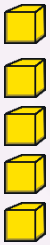
7	5

What happened in the tens column? What happened in the ones column? Why did this happen?

twinkl.com

Space Race

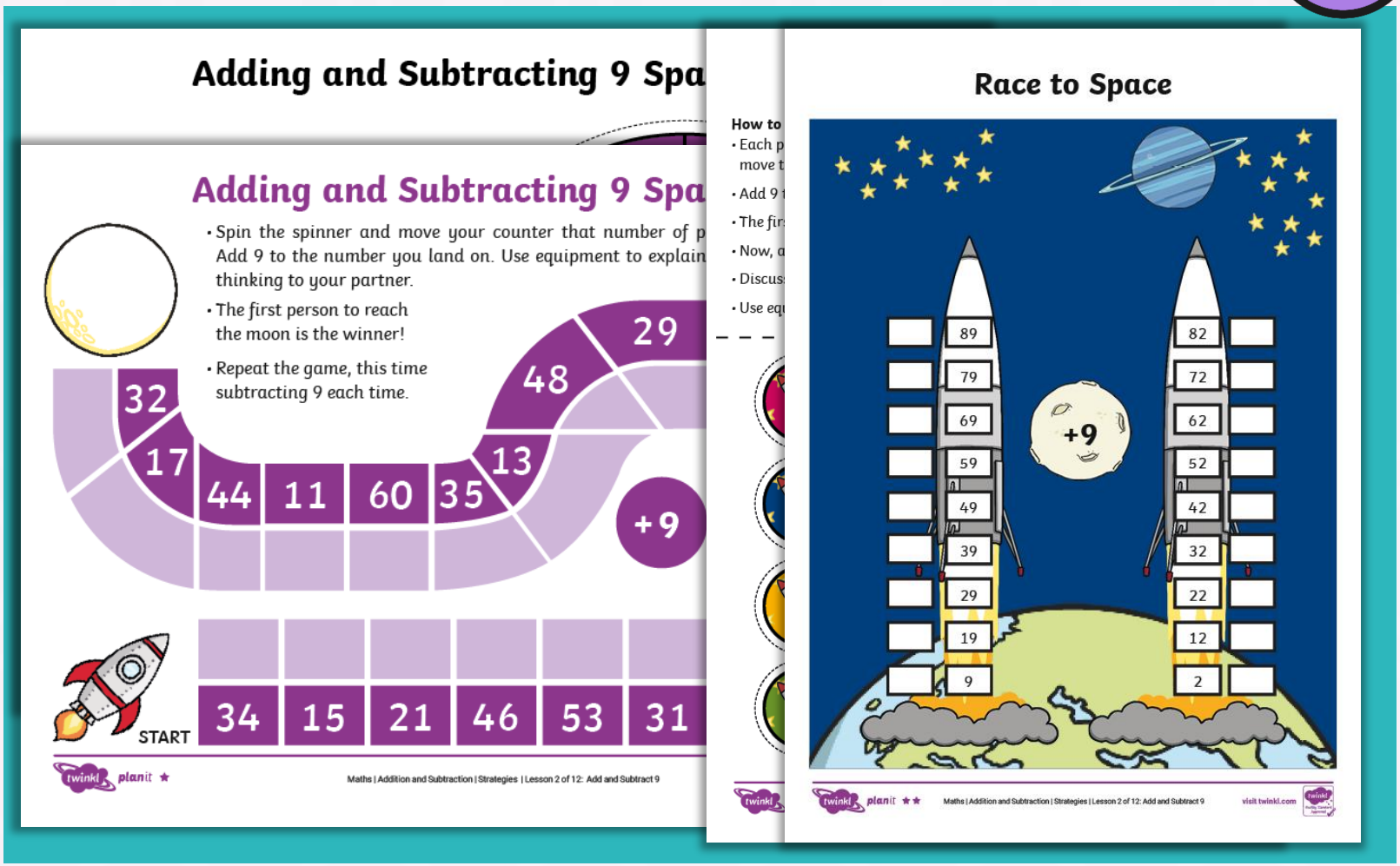

Adding and Subtracting 9 Spa

Adding and Subtracting 9 Spa

- Spin the spinner and move your counter that number of p
  Add 9 to the number you land on. Use equipment to explain
  thinking to your partner.
- The first person to reach
  the moon is the winner!
- Repeat the game, this time
  subtracting 9 each time.

32 17 44 11 60 35 13 48 29

+9

START 34 15 21 46 53 31

twinkl planit ★

Maths | Addition and Subtraction | Strategies | Lesson 2 of 12: Add and Subtract 9

How to

- Each p
  move t
- Add 9
- The fir
- Now, a
- Discus
- Use eq

Race to Space

89 79 69 59 49 39 29 19 9

+9

82 72 62 52 42 32 22 12 2

twinkl planit ★★

Maths | Addition and Subtraction | Strategies | Lesson 2 of 12: Add and Subtract 9

visit twinkl.com

twinkl.com

Diving into Mastery

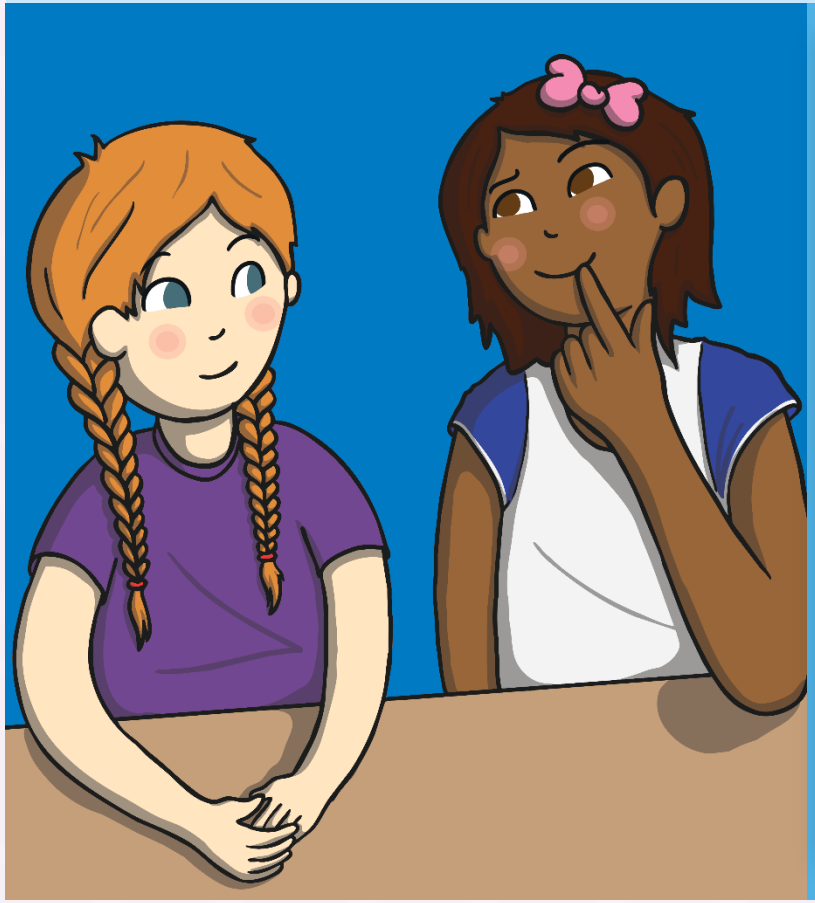

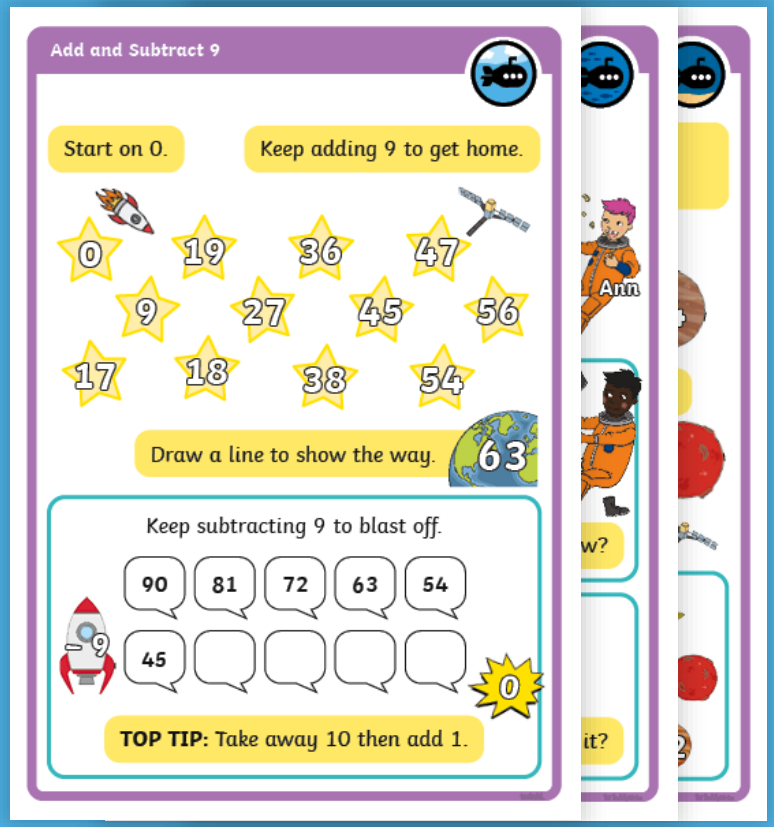

Dive in by completing your own activity!

twinkl.com

Space Spotting

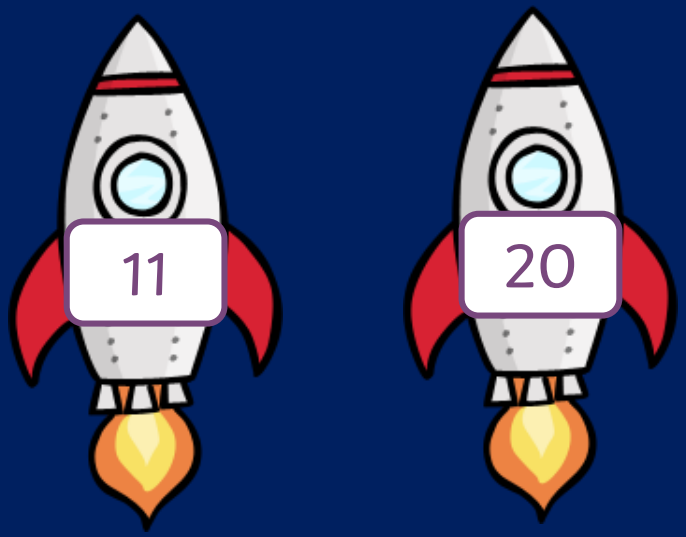

Whole Class

Do the numbers differ by 9?
Explain how you know.

Reveal

twinkl.com

Space Spotting

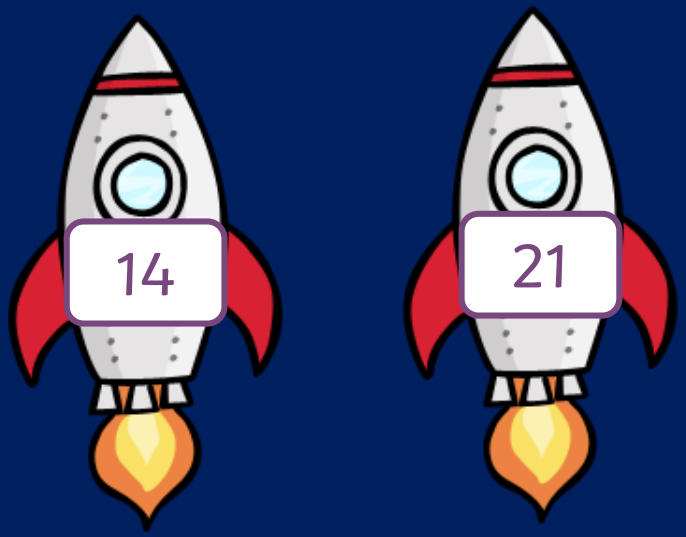

Whole Class

Do the numbers differ by 9?
Explain how you know.

Reveal

twinkl.com

Space Spotting

Whole Class

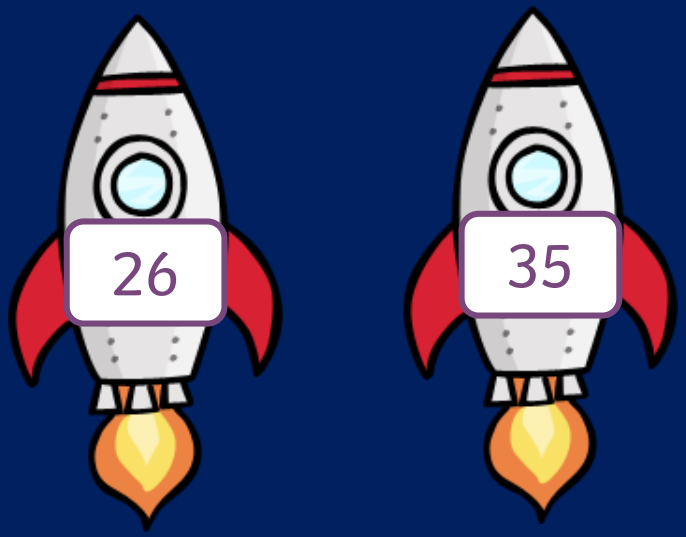

Do the numbers differ by 9?
Explain how you know.

Reveal

twinkl.com

Space Spotting

Whole Class

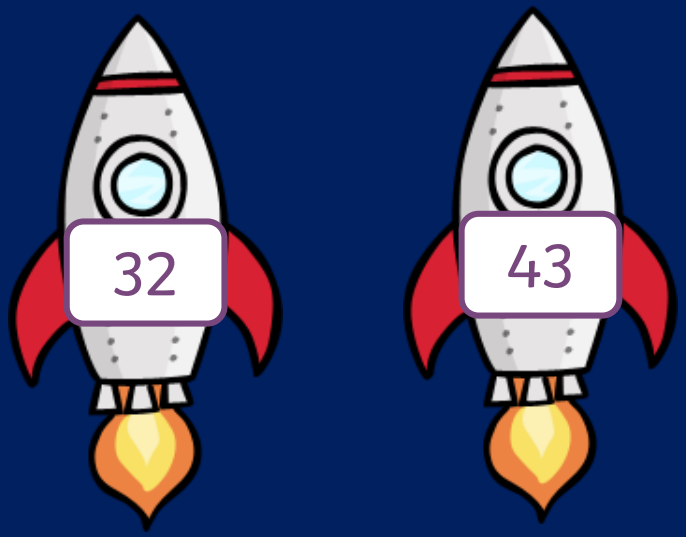

Do the numbers differ by 9?
Explain how you know.

Reveal

twinkl.com

Space Spotting

Whole Class

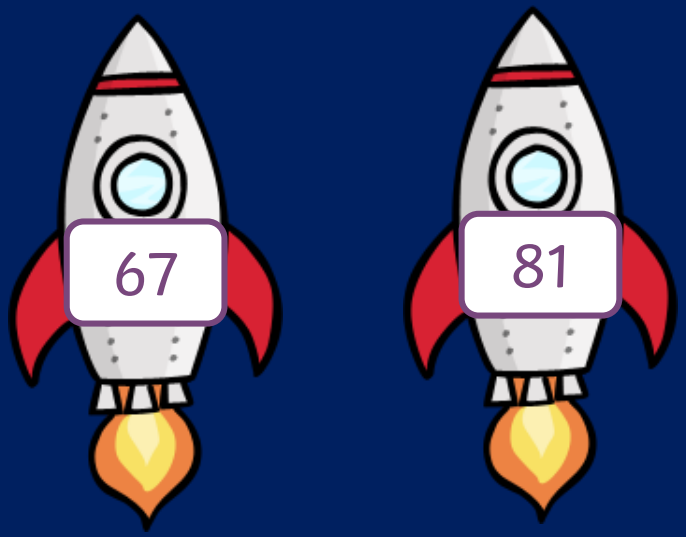

Do the numbers differ by 9?
Explain how you know.

Reveal

twinkl.com

Space Spotting

Whole Class

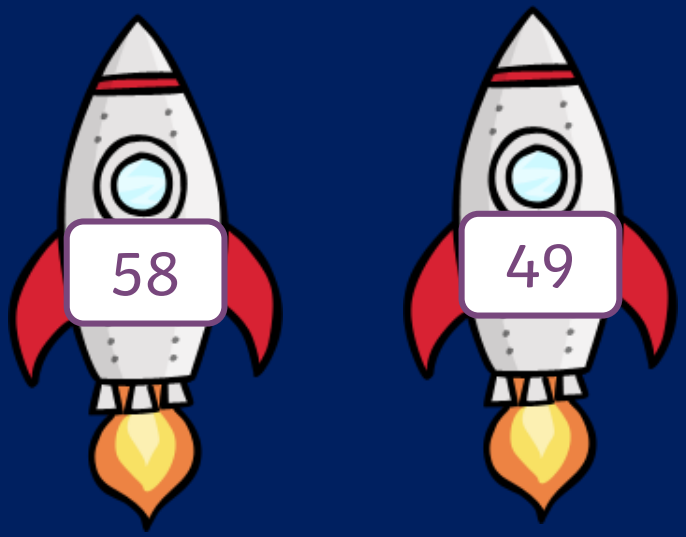

Do the numbers differ by 9?
Explain how you know.

Reveal

twinkl.com

Space Spotting

Whole Class

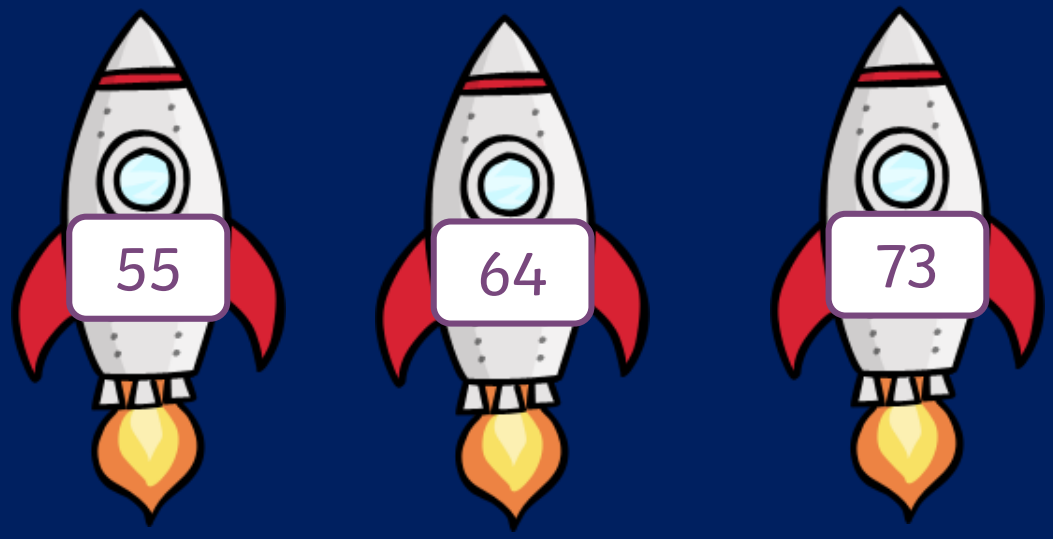

Do the numbers differ by 9?
Explain how you know.

Reveal

twinkl.com

Aim

- To add and subtract 9 from any 2-digit number.

Success Criteria

- I can add 9.
- I can subtract 9.
- I can spot a pattern.
- I can explain the pattern and use it to help me.

twinkl.com

twinkl

twinkl
Quality Standard
Approved