Maths

Addition and Subtraction

Need a coherently planned sequence of lessons to complement this resource?

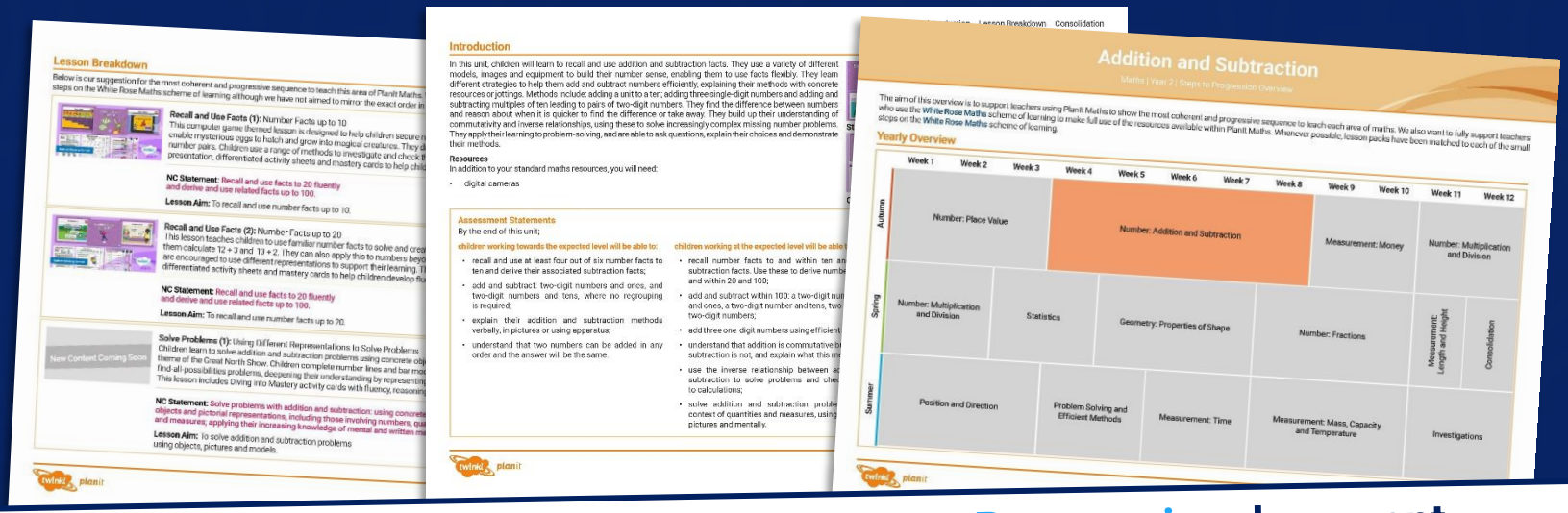

See our Addition and Subtraction Steps to Progression document.

Twinkl PlanIt is our award-winning scheme of work with over 4000 resources.

twinkl planit

twinkl.com

Using the Inverse to Check Calculations

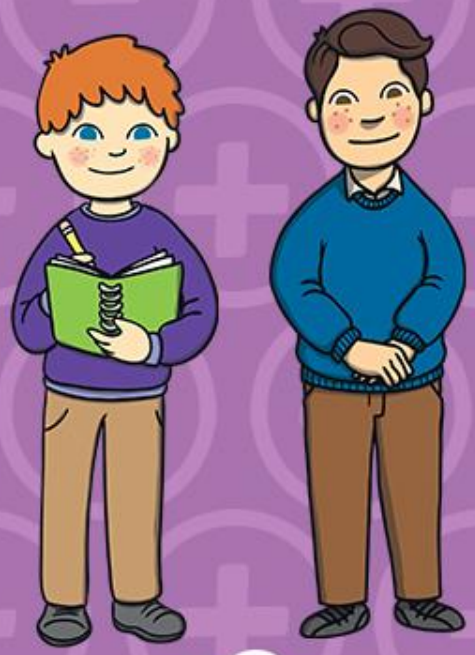

twinkl

twinkl Quality Standard Approved

Aim

- To use the inverse relationship to check calculations.

Success Criteria

- I can write an inverse calculation for addition and subtraction.
- I can use addition to check subtraction calculations.
- I can use subtraction to check addition calculations.

twinkl.com

Remember It

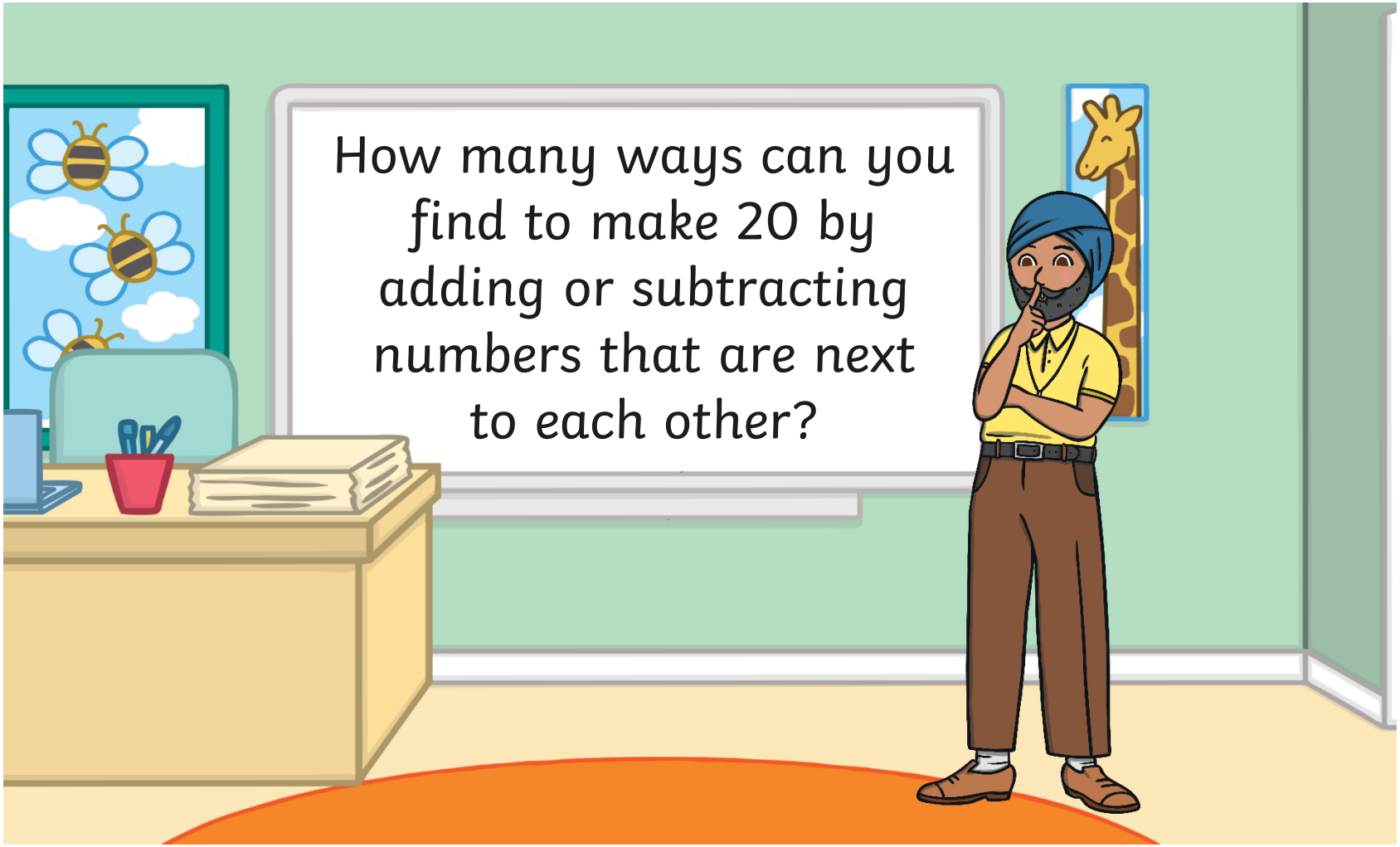

twinkl.com

Remember It

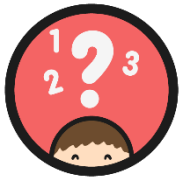

20 – 0 = 20

20	0	4	14	10
4	3	12	16	9
19	1	1	2	8
8	0	15	3	14
10	2	13	9	17

twinkl.com

Remember It

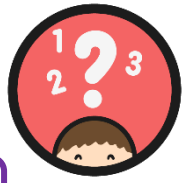

20 – 0 = 20

2 + 18 = 20

19 + 1 = 20

There may be other solutions. Did you find any more?

20	0	12	14	11
4	3	4	16	9
19	1	1	2	8
8	18	15	1	14
12	2	13	19	17

twinkl.com

Ingrid Inverses

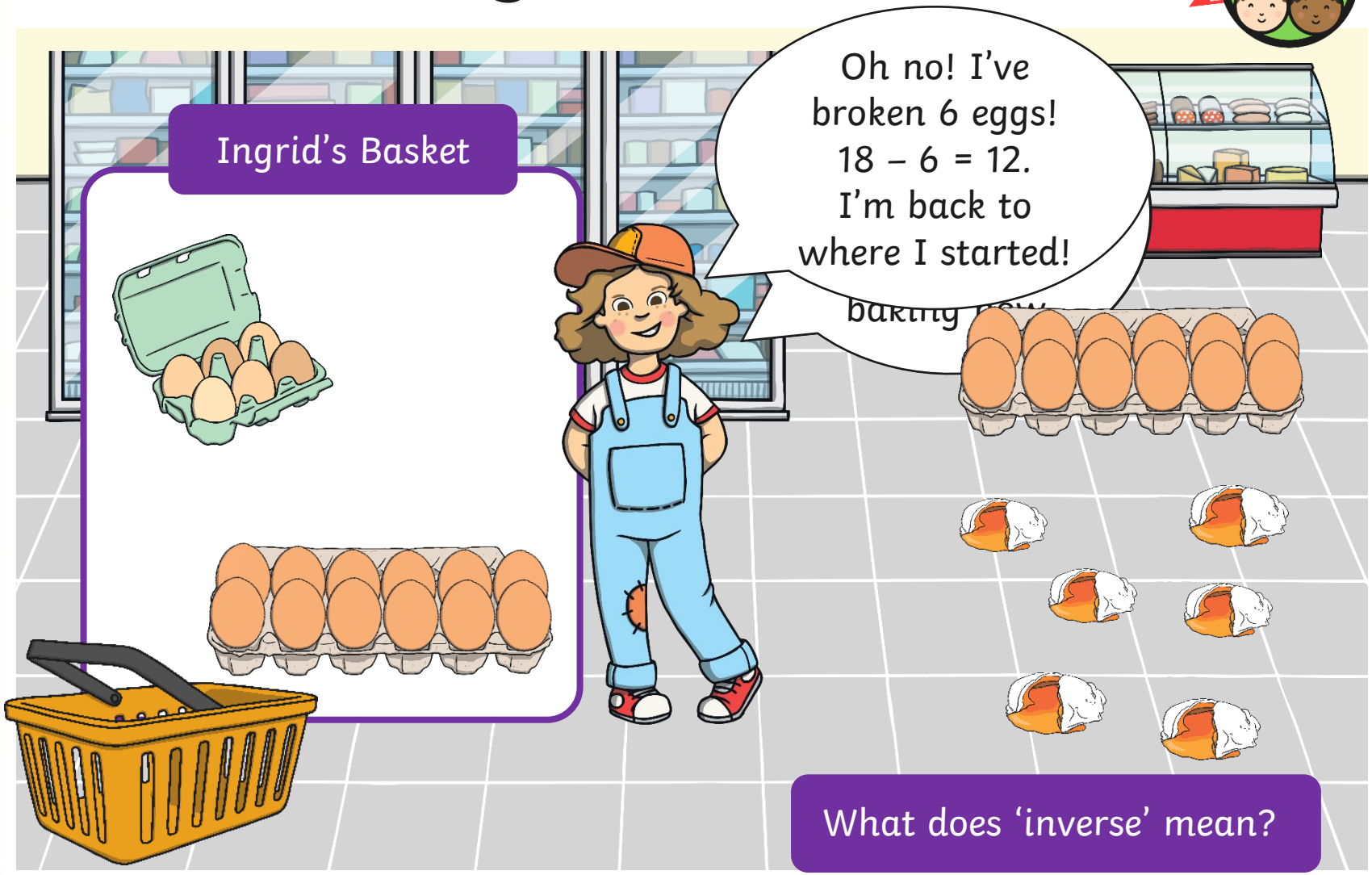

Whole Class

What does 'inverse' mean?

twinkl.com

Ingrid Inverses

Whole Class

12 + 6 = 18

18 - 6 = 12

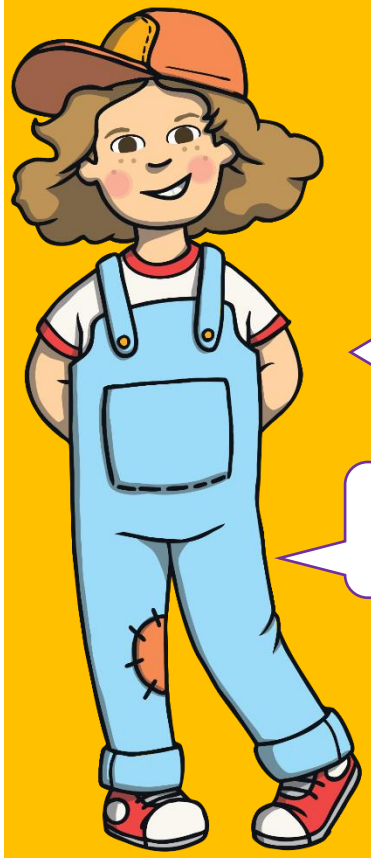

What do you notice?

What's the same? What's different?

If I subtract the amount I added, I get back to where I started.

+ and - are inverses.

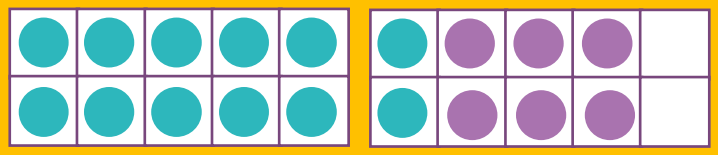

18	
12	6

twinkl.com

Ingrid Inverses

Whole Class

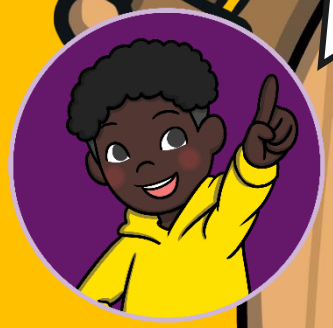

Ingrid, I've bought you a pack of cards!

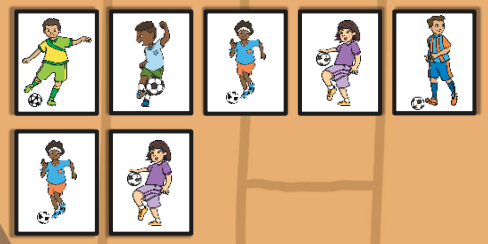

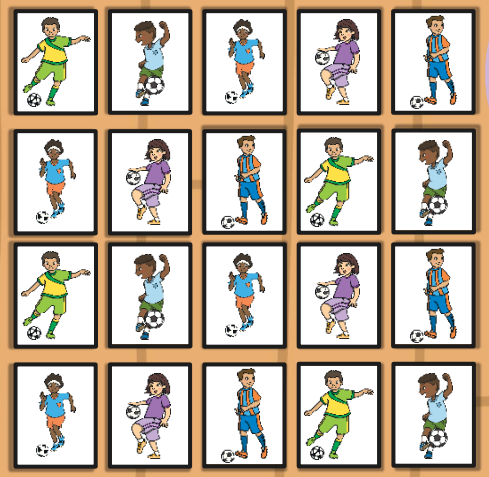

Great! There are 7 in a pack.

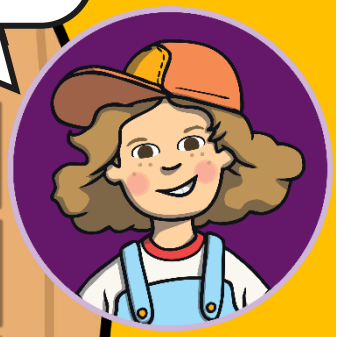

13 + 7 = 20.
I'm back to where I started!

twinkl.com

Ingrid Inverses

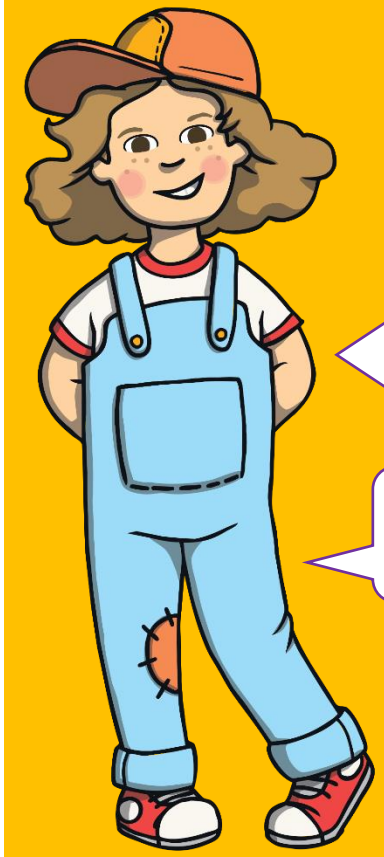

Whole Class

20 - 7 = 13

13 + 7 = 20

What do you notice?

What's the same? What's different?

If I subtract the amount I added, I get back to where I started.

+ and - are inverses.

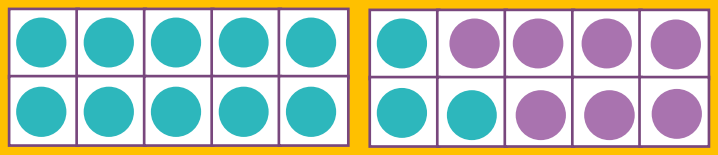

20	
13	7

twinkl.com

Charley Cheat and Honest Hamish

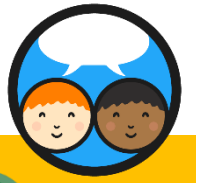

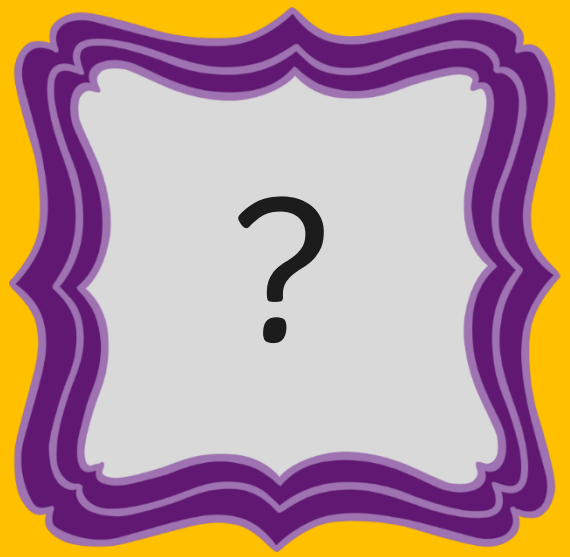

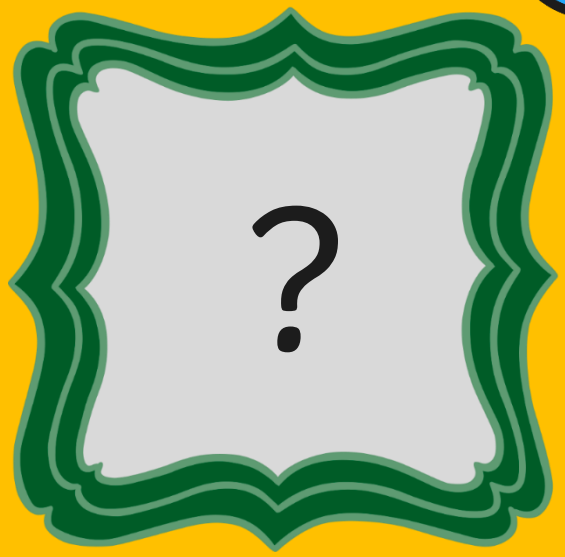

This is Charley Cheat.
Charley cheats at everything!

He likes to give incorrect answers and pretend that they are true but we are on to him!

We can check an inverse to see if he's cheated!

Honest Hamish never cheats. He always answers honestly.

Check using the inverse to see who you're dealing with!

twinkl.com

Whose Work?

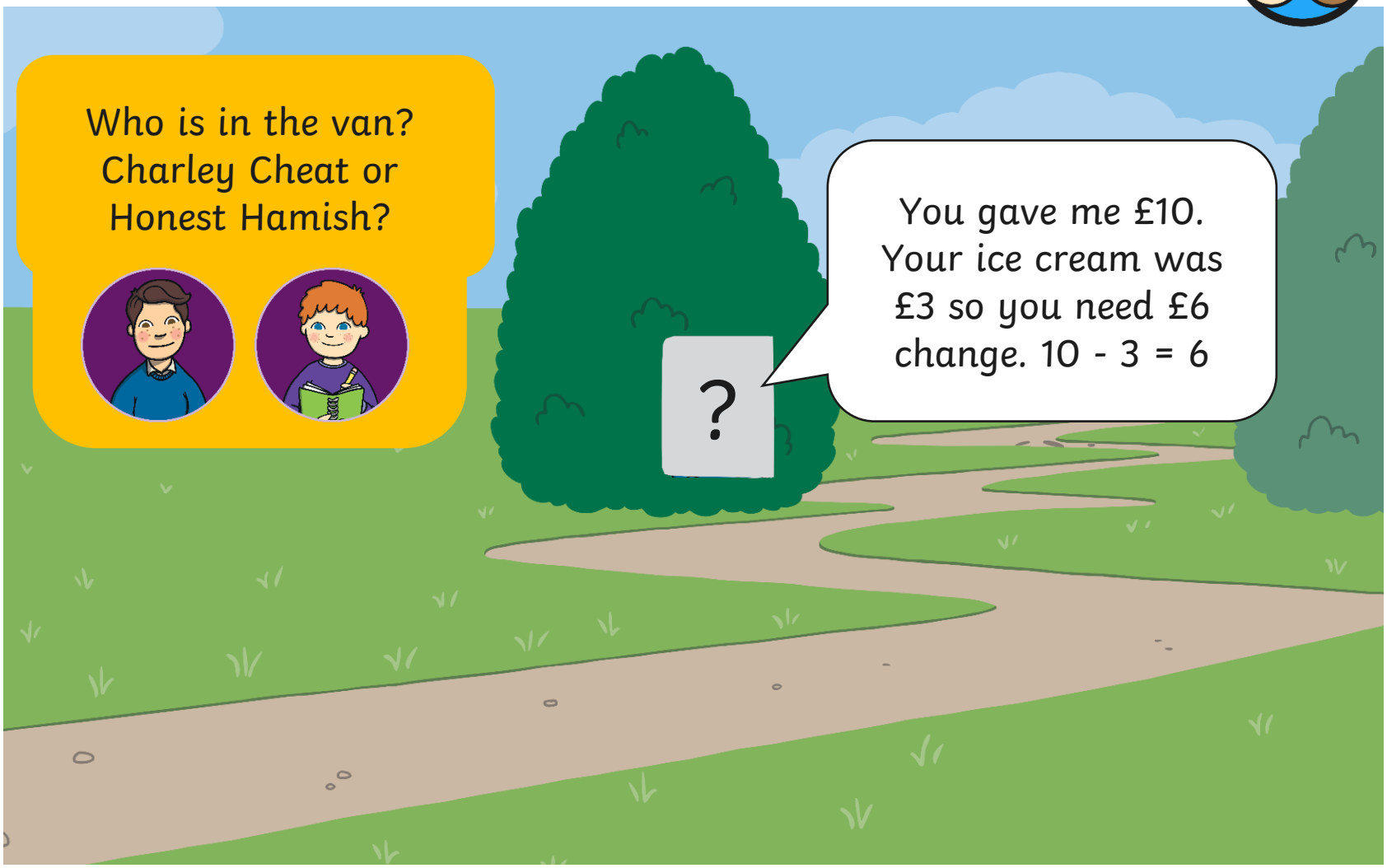

twinkl.com

Whose Work?

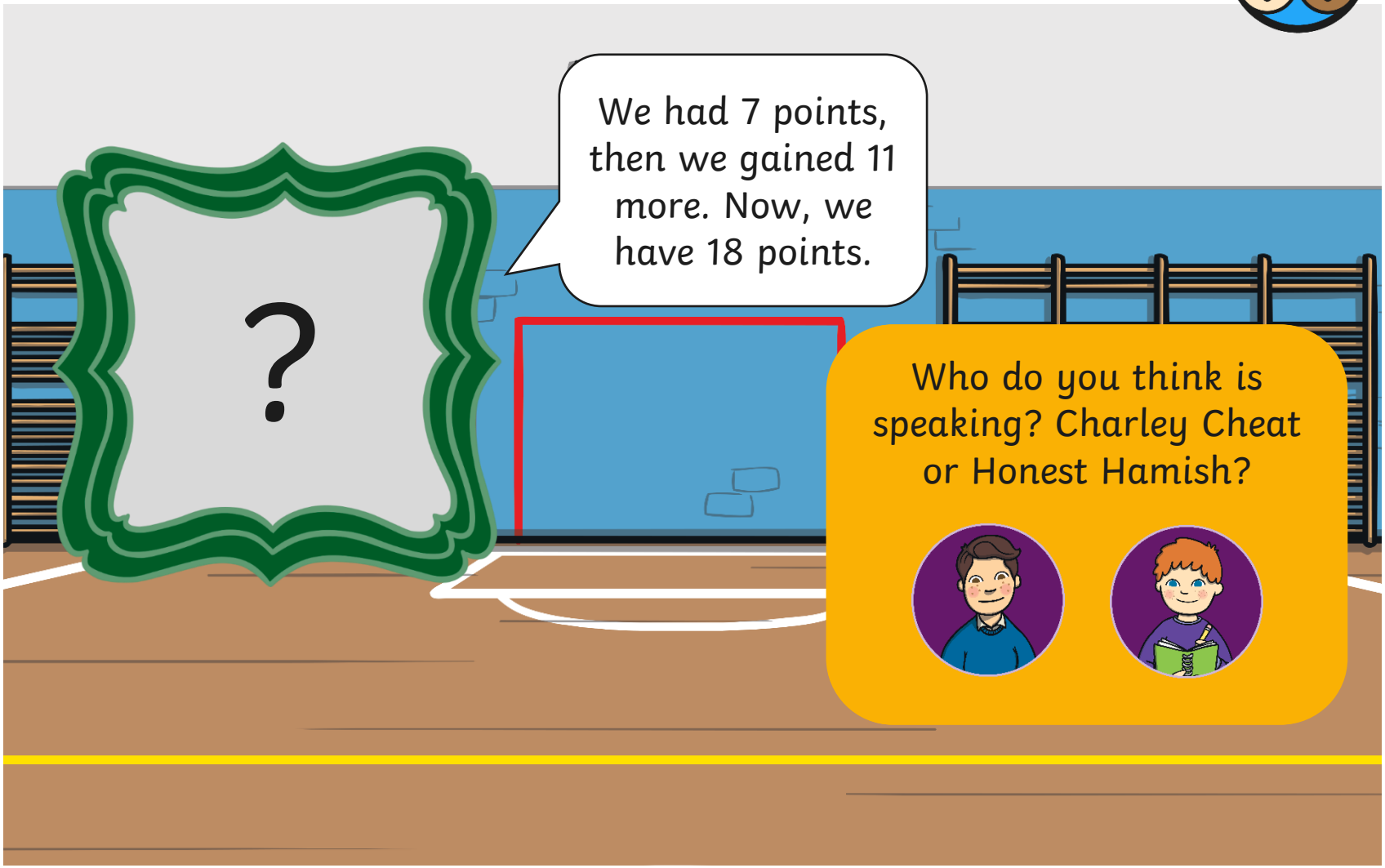

twinkl.com

Whose Work?

Whole Class

Who does this work belong to:
Charley Cheat or Honest Hamish?

$$5 + 15 = 19$$

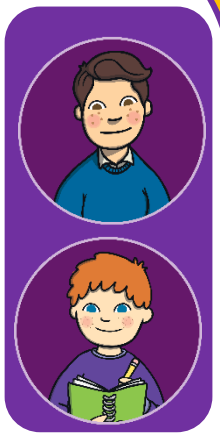

Don't answer until you're sure!

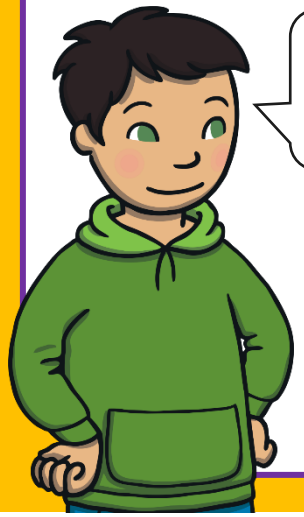

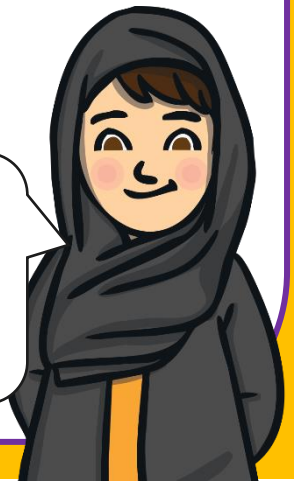

Charley Cheat!

I could tell it was Charley Cheat because 19 - 5 = 14 not 15.

Click here when you're sure whose work it is.

Can you write a correct inverse sentence?

twinkl.com

Whose Work?

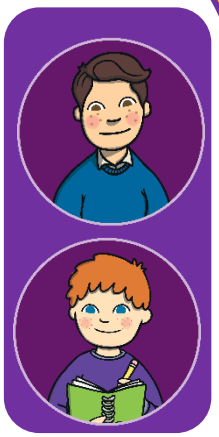

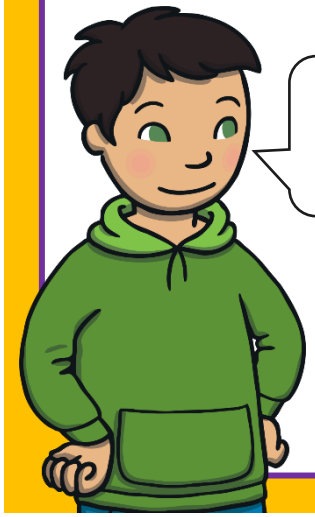

Whole Class

Who does this work belong to:
Charley Cheat or Honest Hamish?

$$20 - 6 = 4$$

Don't answer until you're sure!

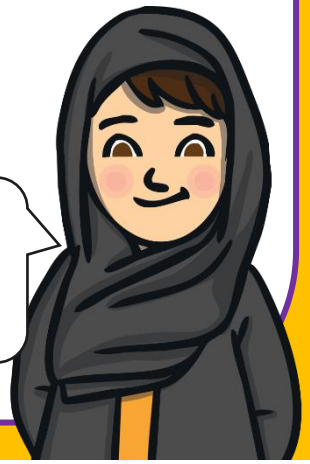

Charley Cheat!

6 + 4 = 10, not 20!

Click here when you're sure whose work it is.

Can you write a correct inverse sentence?

twinkl.com

Whose Work?

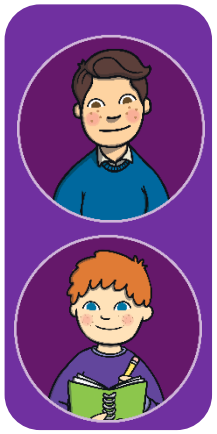

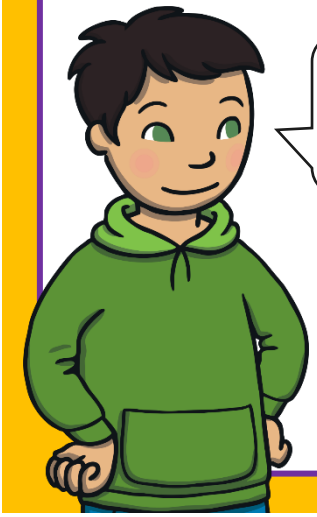

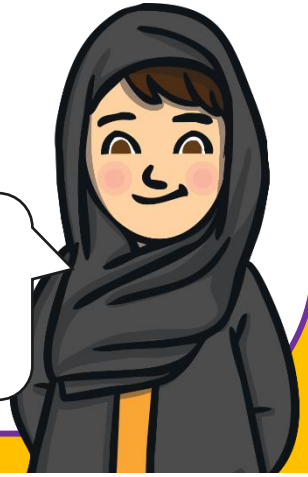

Whole Class

Who does this work belong to:
Charley Cheat or Honest Hamish?

$$18 - 7 = 11$$

Don't answer until you're sure!

Honest Hamish!

7 + 11 = 18
Well done, Hamish!

Click here when you're sure whose work it is.

Can you write a correct inverse sentence?

twinkl.com

Charley Cheat or Honest Hamish?

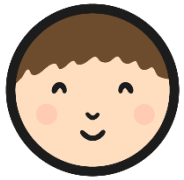

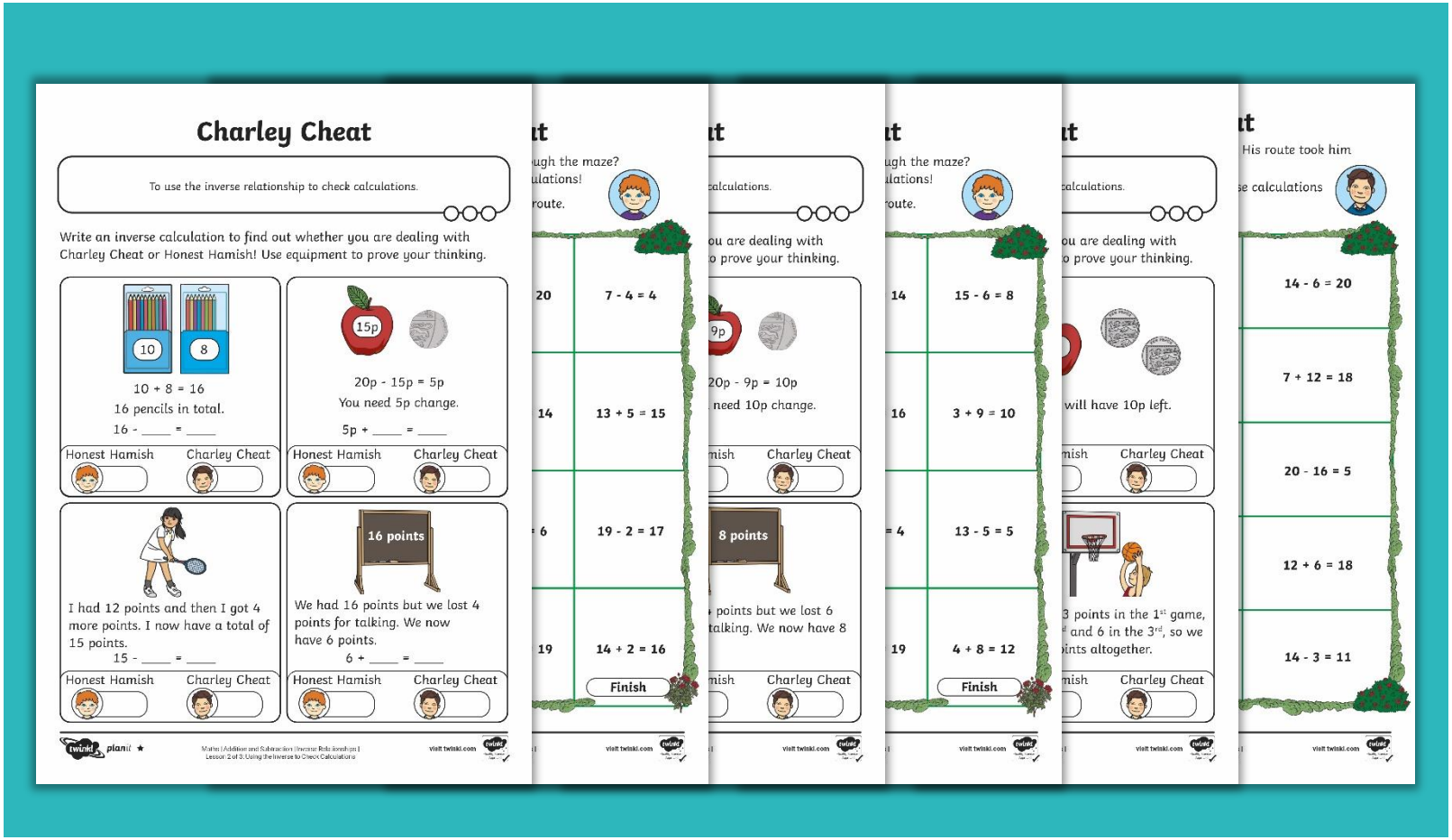

Charley Cheat

To use the inverse relationship to check calculations.

Write an inverse calculation to find out whether you are dealing with Charley Cheat or Honest Hamish! Use equipment to prove your thinking.

10 8

10 + 8 = 16

16 pencils in total.

16 - ____ = ____

Honest Hamish Charley Cheat

15p

20p - 15p = 5p

You need 5p change.

5p + ____ = ____

Honest Hamish Charley Cheat

I had 12 points and then I got 4 more points. I now have a total of 15 points.

15 - ____ = ____

Honest Hamish Charley Cheat

16 points

We had 16 points but we lost 4 points for talking. We now have 6 points.

6 + ____ = ____

Honest Hamish Charley Cheat

twinkl planit ★ Maths | Addition and Subtraction | Inverse Relationships | Lesson 2 of 3: Using the Inverse to Check Calculations visit twinkl.com

ugh the maze?
ulations!
route.

20	7 - 4 = 4
14	13 + 5 = 15
6	19 - 2 = 17
19	14 + 2 = 16

Finish

calculations.

ou are dealing with
o prove your thinking.

9p

20p - 9p = 10p

need 10p change.

mish Charley Cheat

8 points

points but we lost 6
talking. We now have 8

mish Charley Cheat

ugh the maze?
ulations!
route.

14	15 - 6 = 8
16	3 + 9 = 10
4	13 - 5 = 5
19	4 + 8 = 12

Finish

calculations.

ou are dealing with
o prove your thinking.

will have 10p left.

mish Charley Cheat

3 points in the 1st game,
and 6 in the 3rd, so we
ints altogether.

mish Charley Cheat

His route took him

se calculations

14 - 6 = 20
7 + 12 = 18
20 - 16 = 5
12 + 6 = 18
14 - 3 = 11

twinkl.com

Diving into Mastery

Dive in by completing your own activity!

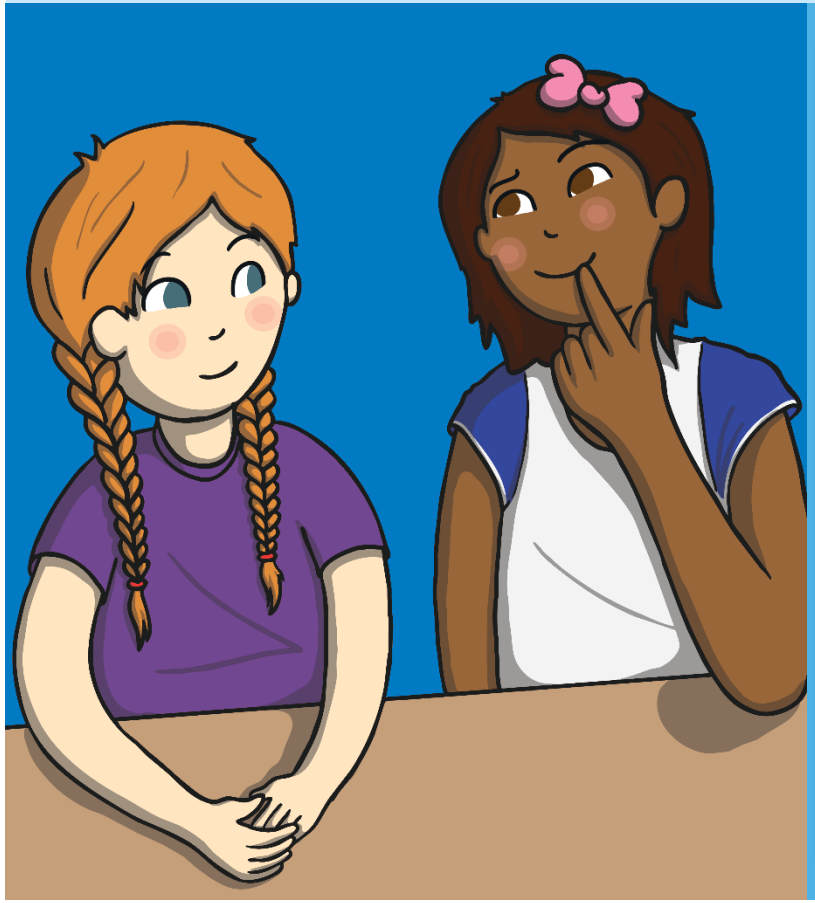

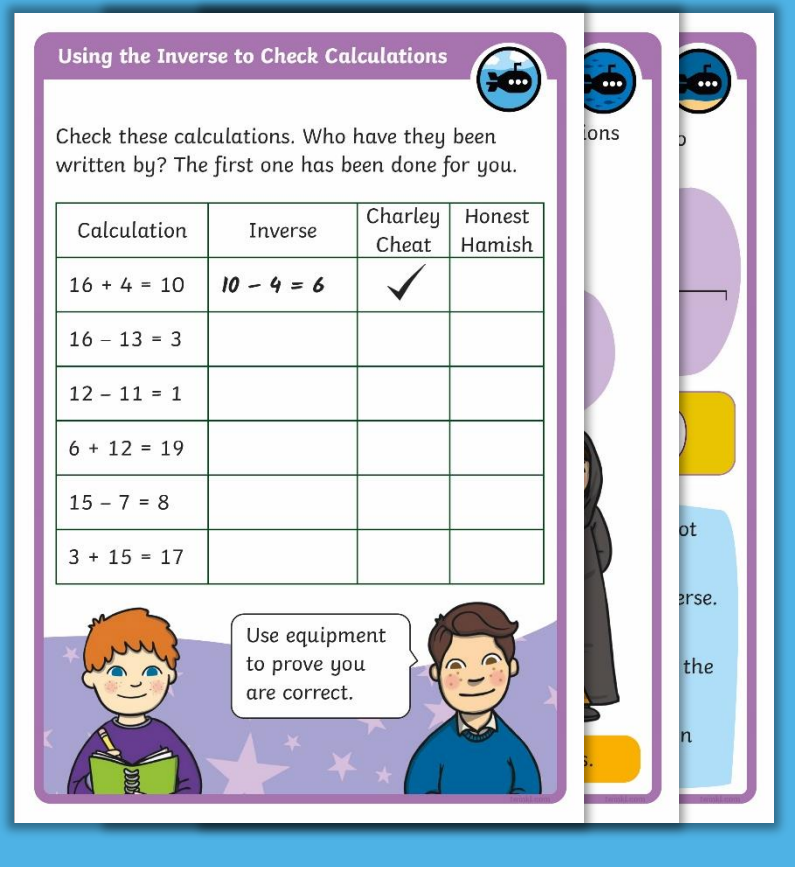

Using the Inverse to Check Calculations

Check these calculations. Who have they been written by? The first one has been done for you.

Calculation	Inverse	Charley Cheat	Honest Hamish
16 + 4 = 10	10 – 4 = 6	✓	
16 – 13 = 3			
12 – 11 = 1			
6 + 12 = 19			
15 – 7 = 8			
3 + 15 = 17			

Use equipment to prove you are correct.

twinkl.com

Whose Work Again?

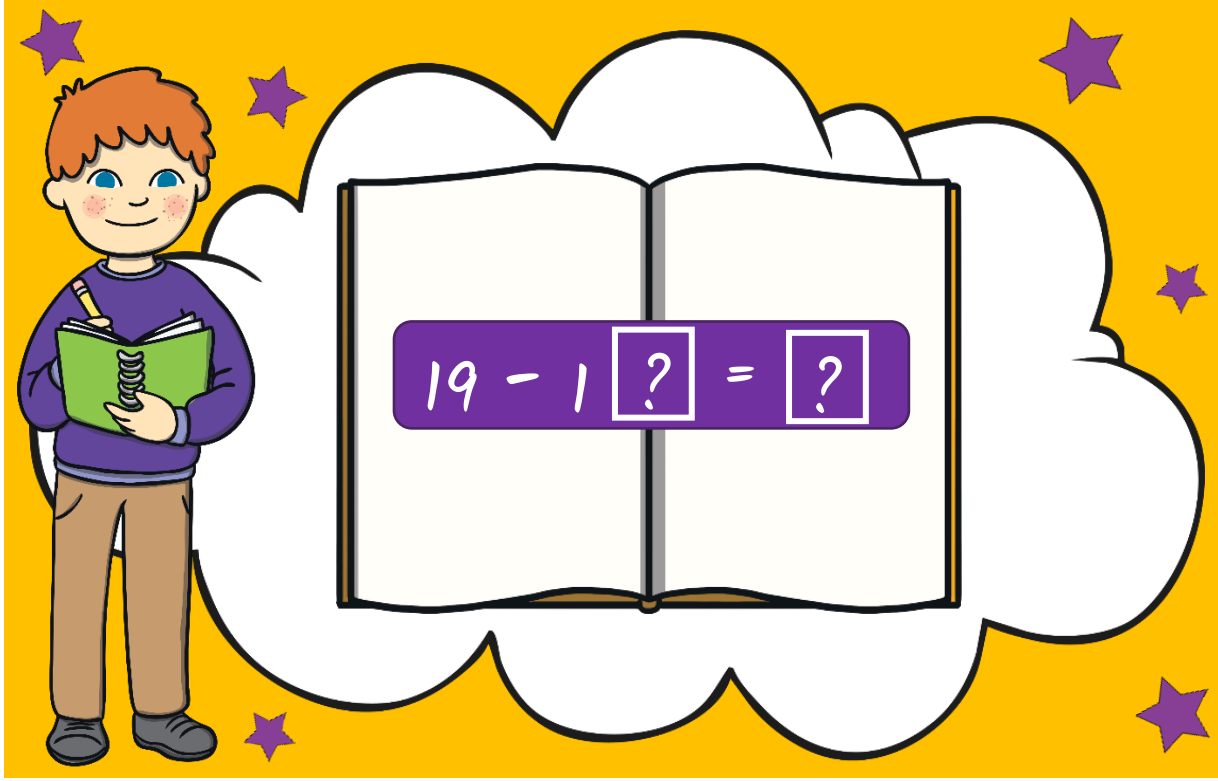

Whole Class

This work belongs to Honest Hamish.

Which numbers could you use to fill in the blank spaces?

Can you find all the different ways to solve this?

19 – 10 = 9

19 – 11 = 8

19 – 12 = 7

19 – 13 = 6

19 – 14 = 5

19 – 15 = 4

19 – 16 = 3

19 – 17 = 2

19 – 18 = 1

twinkl.com

Aim

- To use the inverse relationship to check calculations.

Success Criteria

- I can write an inverse calculation for addition and subtraction.
- I can use addition to check subtraction calculations.
- I can use subtraction to check addition calculations.

twinkl.com

twinkl

twinkl
Quality Standard
Approved