Year 2 Maths Revision

Missing Number

Fill in the missing number:

2 + 5 + 8 = _____

6 + 3 + 4 = _____

9 + 9 + 1 = _____

33 + 6 = _____

30 + 20 = _____

47 - 5 = _____

20 + _____ = 40

90 - _____ = 40

Tally Chart

This tally chart shows the different colours in a bag of sweets. Fill in the missing boxes:

Colour	Tally	Number
red		4
green		5
orange	𝍸 ||	
yellow		8
purple	|||	

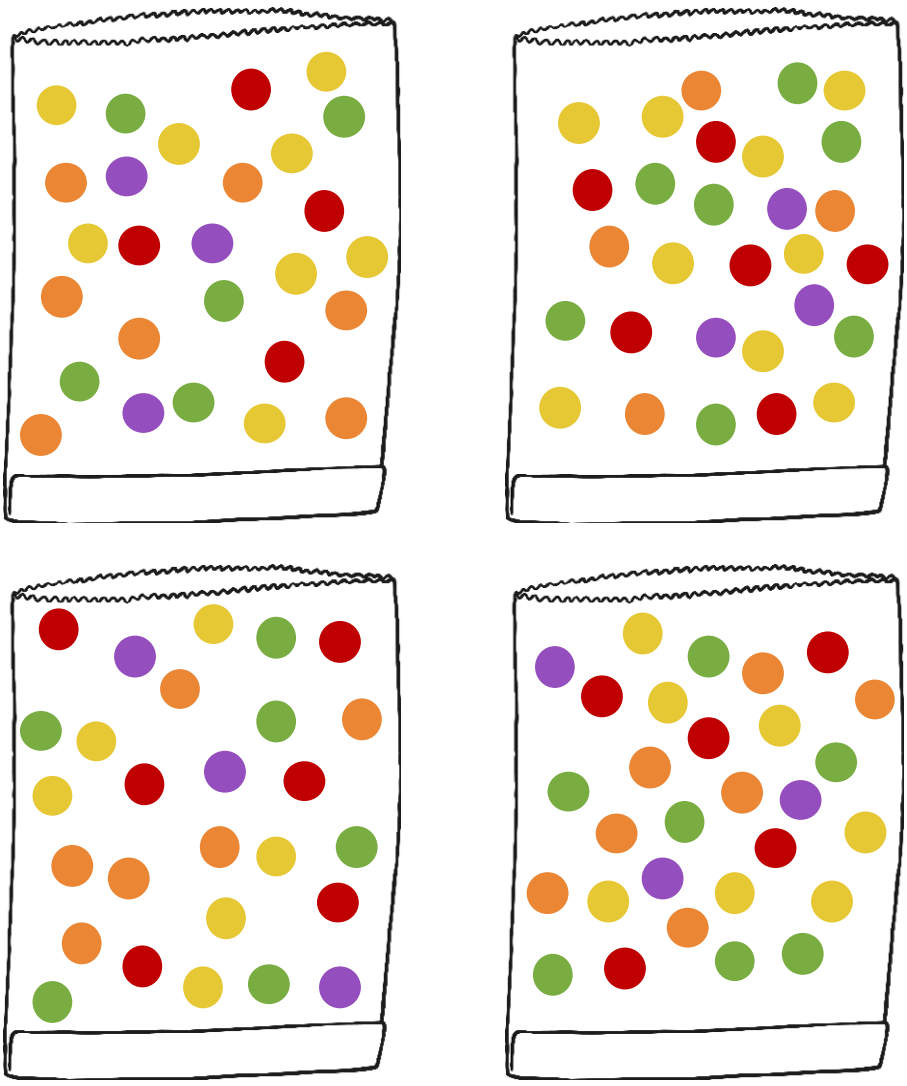

Which bag shows the sweets in the tally chart?

Interpreting Tally Charts

Which is the most common colour?

_____

Which is the least common colour?

_____

How many more yellow sweets are there than purple sweets?

_____

How many sweets are in the packet altogether?

_____

visit twinkl.com

Shapes

Which are correct?

1. A cylinder has a curved face.
2. A cylinder has four vertices.
3. A cylinder has six faces.
4. A cylinder has two circular faces. **Answer:** _____

What Shape am I Thinking of?

I'm thinking of a 2D shape. It has 6 sides. It has 6 corners. What is my shape?

_____

I'm thinking of a 2D shape. It has 4 sides. It has 4 corners. What is my shape? What else does Daisy need to tell us about her shape so we can be certain what it is?

_____

Shape Sorting

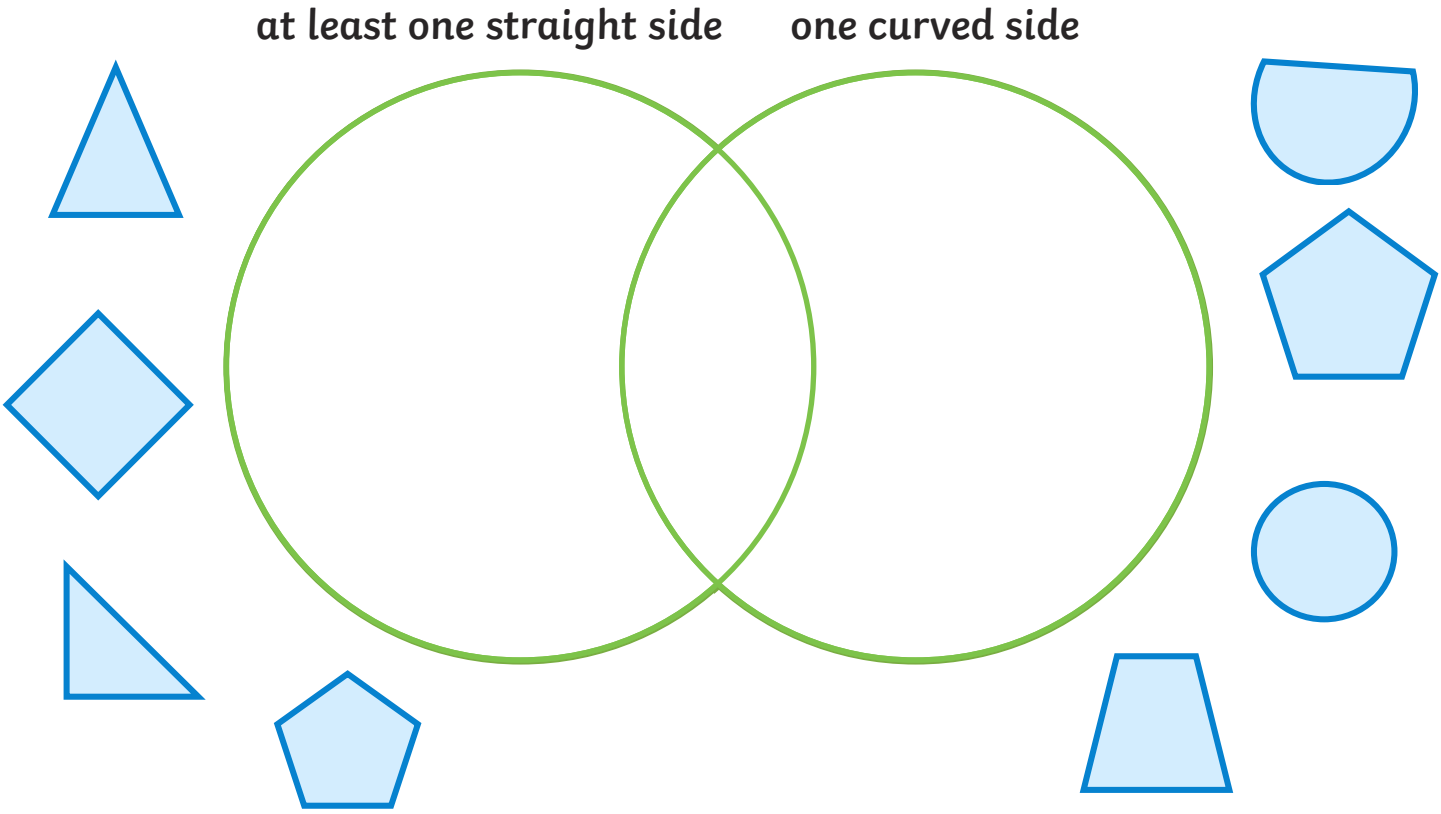

Sort these shapes into the Venn diagram:

visit twinkl.com

Rotation

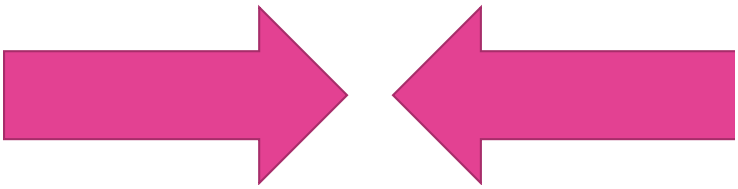

This arrow has been rotated clockwise. How far has the arrow been rotated?

1. quarter turn
2. half turn
3. three-quarter turn
4. full turn

Answer: _____

Word Problems

Bruno the dog, has 23 biscuits in his treat box. His owner gives him 8. How many biscuits are left in the box?

_____

Priya bakes some cakes for the summer fair. She sells 14. She has 10 left over. How many cakes did she bake?

_____

There are 8 passengers on the bus. At the first stop, 3 more get on. At the second stop 2 more get on. How many passengers are on the bus now?

_____

There are 28 children in Class 2. At playtime, 12 children choose to play football. How many children do not play football?

_____

_____

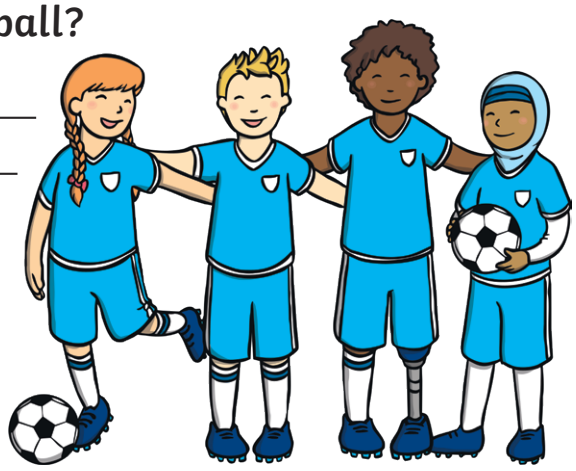

visit twinkl.com

Temperature

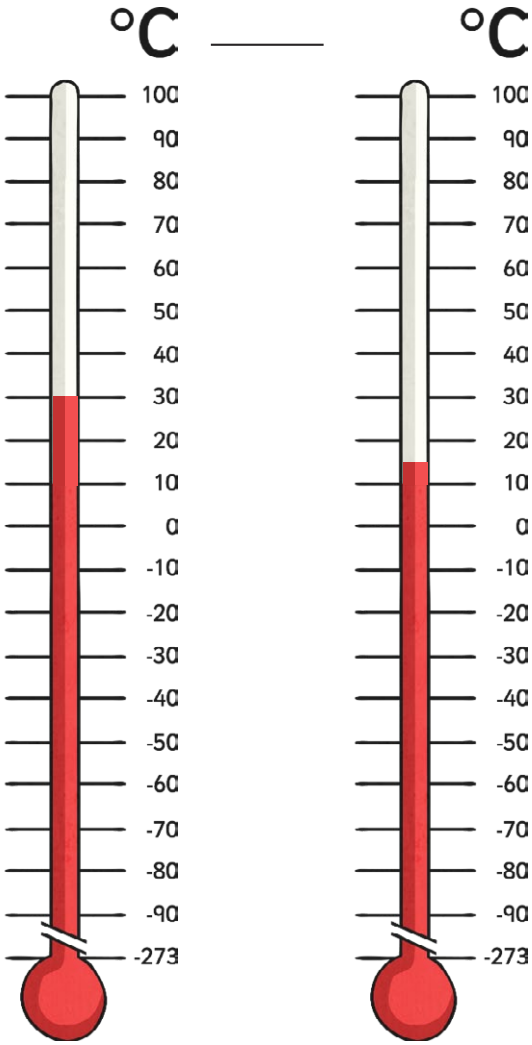

What is the temperature on the thermometers below?

Order

Order these times from shortest to longest:

half an hour

60 minutes

2 hours

45 minutes

shortest

1. _____

2. _____

3. _____

4. _____

longest

Order

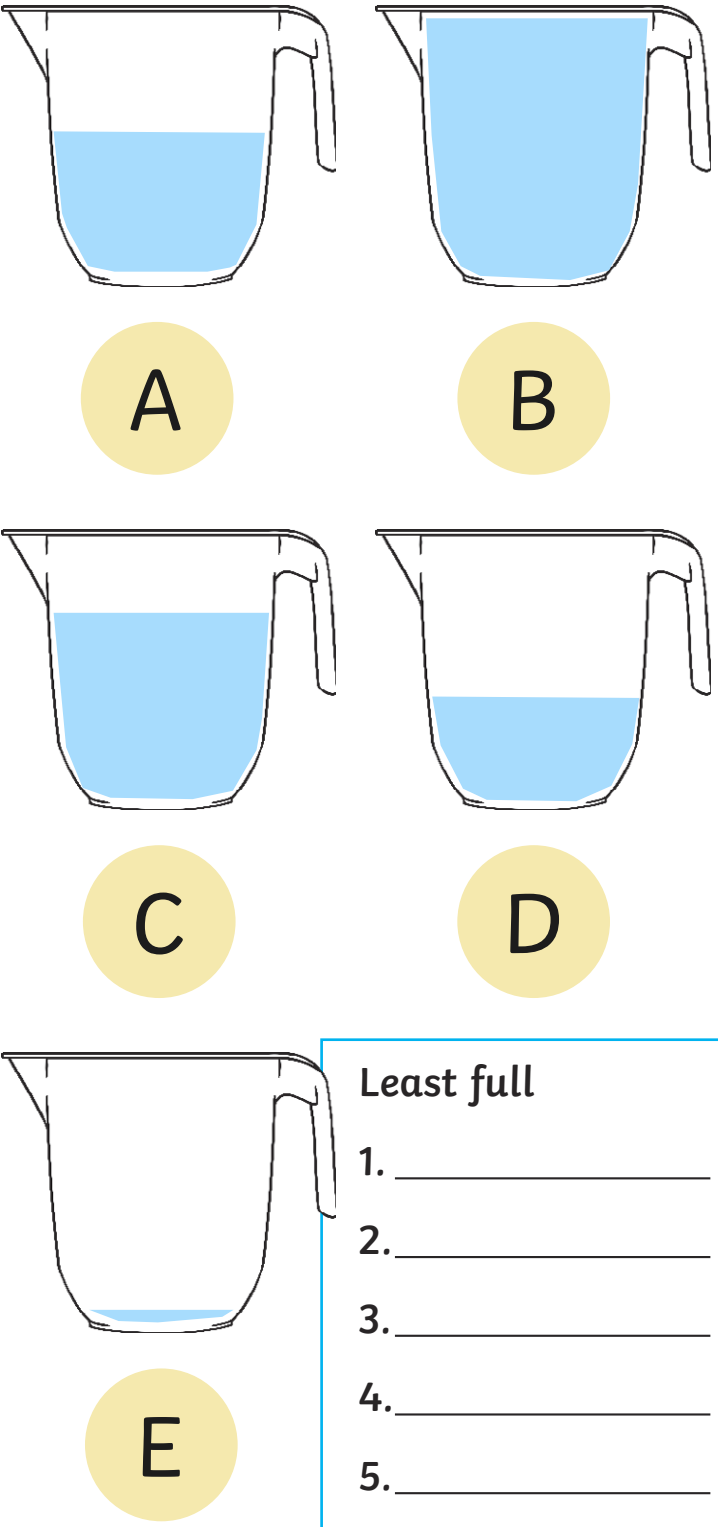

Put these jugs in order from least full to most full:

Least full

1. _____

2. _____

3. _____

4. _____

5. _____

Most full

visit twinkl.com

Word Problems

Nate is doing a maths quiz. He starts the quiz at half past nine and finishes at 10 o'clock. It takes him 2 minutes to answer each question. How many questions does he answer?

_____

_____

Missing Number

Fill in the missing number:

45 + 32 = ____

52 + 37 = ____

28 + 35 = ____

Fill in the missing number:

57 =

50 + _____

40 + _____

30 + _____

_____ + 37

10 + _____

visit twinkl.com

Year 2 Maths Revision Answers

Missing Number

Fill in the missing number:

2 + 5 + 8 = **15**

6 + 3 + 4 = **13**

9 + 9 + 1 = **19**

33 + 6 = **39**

30 + **20** = 50

47 - **5** = 42

20 + **20** = 40

90 - **50** = 40

Tally Chart

This tally chart shows the different colours in a bag of sweets. Fill in the missing boxes:

Colour	Tally	Number
red	||||	4
green	~~||||~~	5
orange	~~||||~~ ||	7
yellow	~~||||~~ |||	8
purple	|||	3

Which bag shows the sweets in the tally chart?

The first bag.

Interpreting Tally Charts

Which is the most common colour?

yellow

Which is the least common colour?

purple

How many more yellow sweets are there than purple sweets?

5

How many sweets are in the packet altogether?

27

visit twinkl.com

Shapes

Which are correct?

1. A cylinder has a curved face.
2. A cylinder has four vertices.
3. A cylinder has six faces.
4. A cylinder has two circular faces. **Answer: 1 and 4**

What Shape am I Thinking of?

I'm thinking of a 2D shape. It has 6 sides. It has 6 corners. What is my shape? **hexagon**

I'm thinking of a 2D shape. It has 4 sides. It has 4 corners. What is my shape? What else does Daisy need to tell us about her shape so we can be certain what it is? **She needs to tell us whether the sides are the same length (square) or not (rectangle).**

Shape Sorting

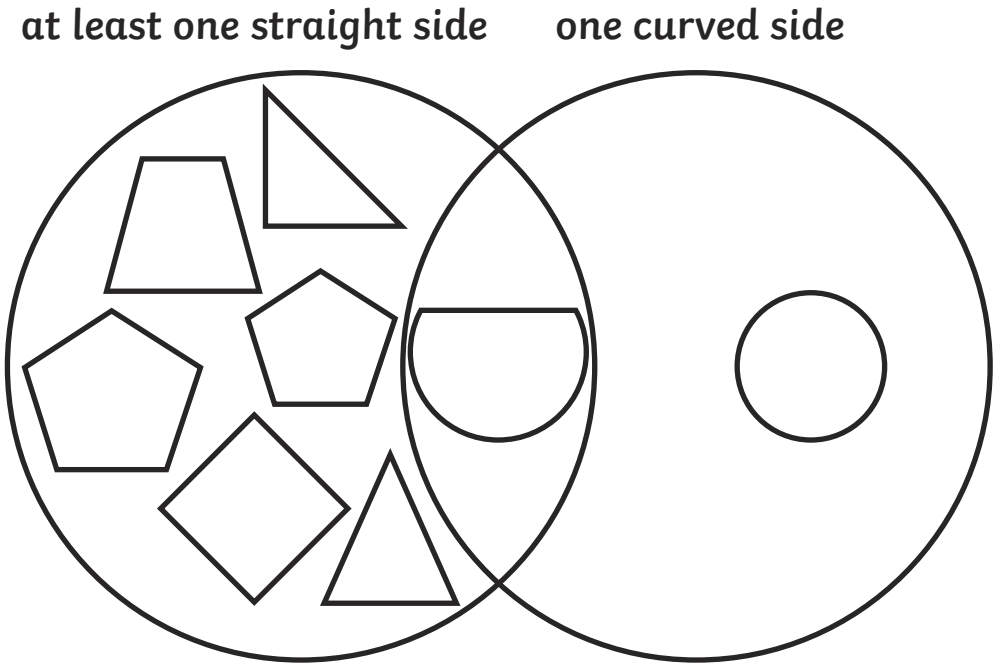

Sort these shapes into the Venn diagram:

visit twinkl.com

Rotation

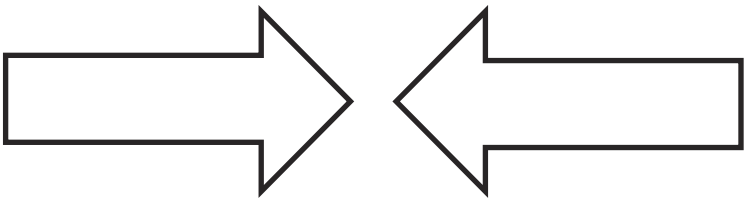

This arrow has been rotated clockwise. How far has the arrow been rotated?

1. quarter turn
2. half turn
3. three-quarter turn
4. full turn

Answer: 2. half turn

Word Problems

Bruno the dog, has 23 biscuits in his treat box. His owner gives him 8. How many biscuits are left in the box?

23 – 8 = 15 treats

Priya bakes some cakes for the summer fair. She sells 14. She has 10 left over. How many cakes did she bake?

14 + 10 = 24 cakes

There are 8 passengers on the bus. At the first stop, 3 more get on. At the second stop 2 more get on. How many passengers are on the bus now?

8 + 3 + 2 = 13 passengers

There are 28 children in Class 2. At playtime, 12 children choose to play football. How many children do not play football?

28 – 12 = 16 children

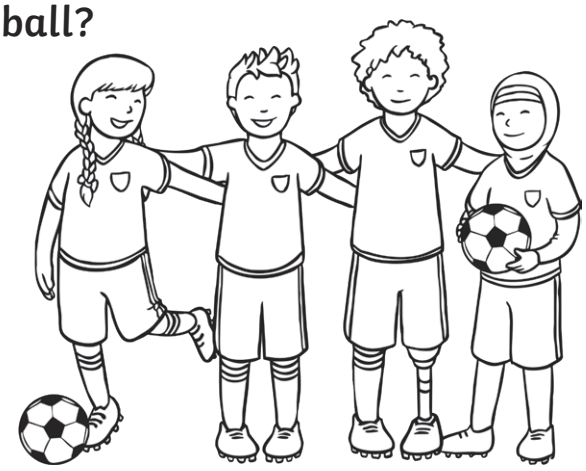

visit twinkl.com

Temperature

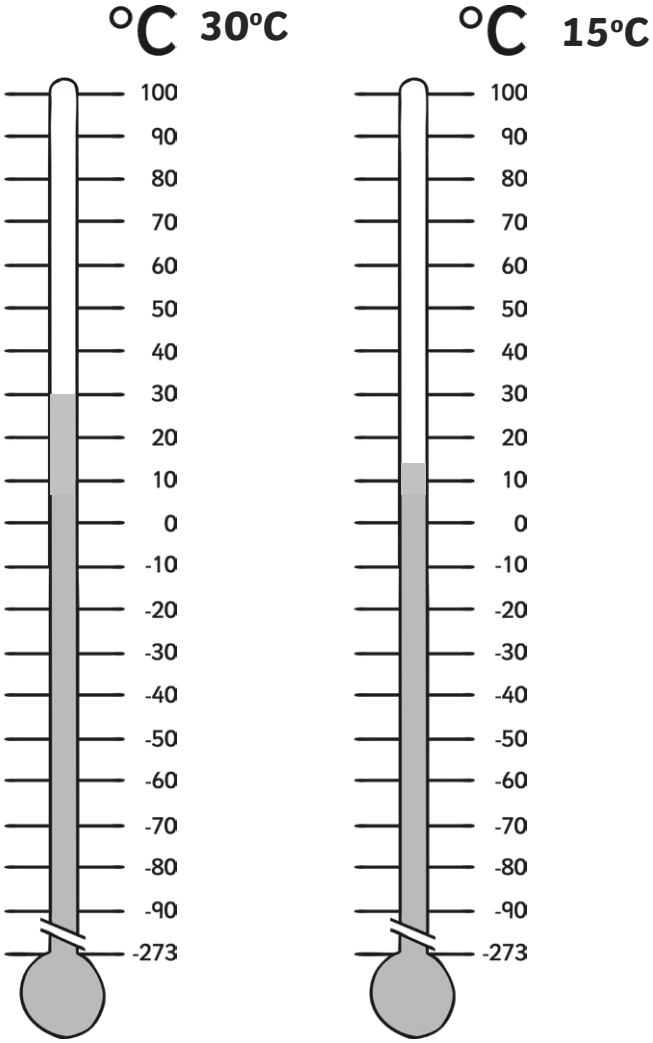

What is the temperature on the thermometers below?

Order

Order these times from shortest to longest:

half an hour

60 minutes

2 hours

45 minutes

shortest

1. half an hour
2. 45 minutes
3. 60 minutes
4. 2 hours

longest

Order

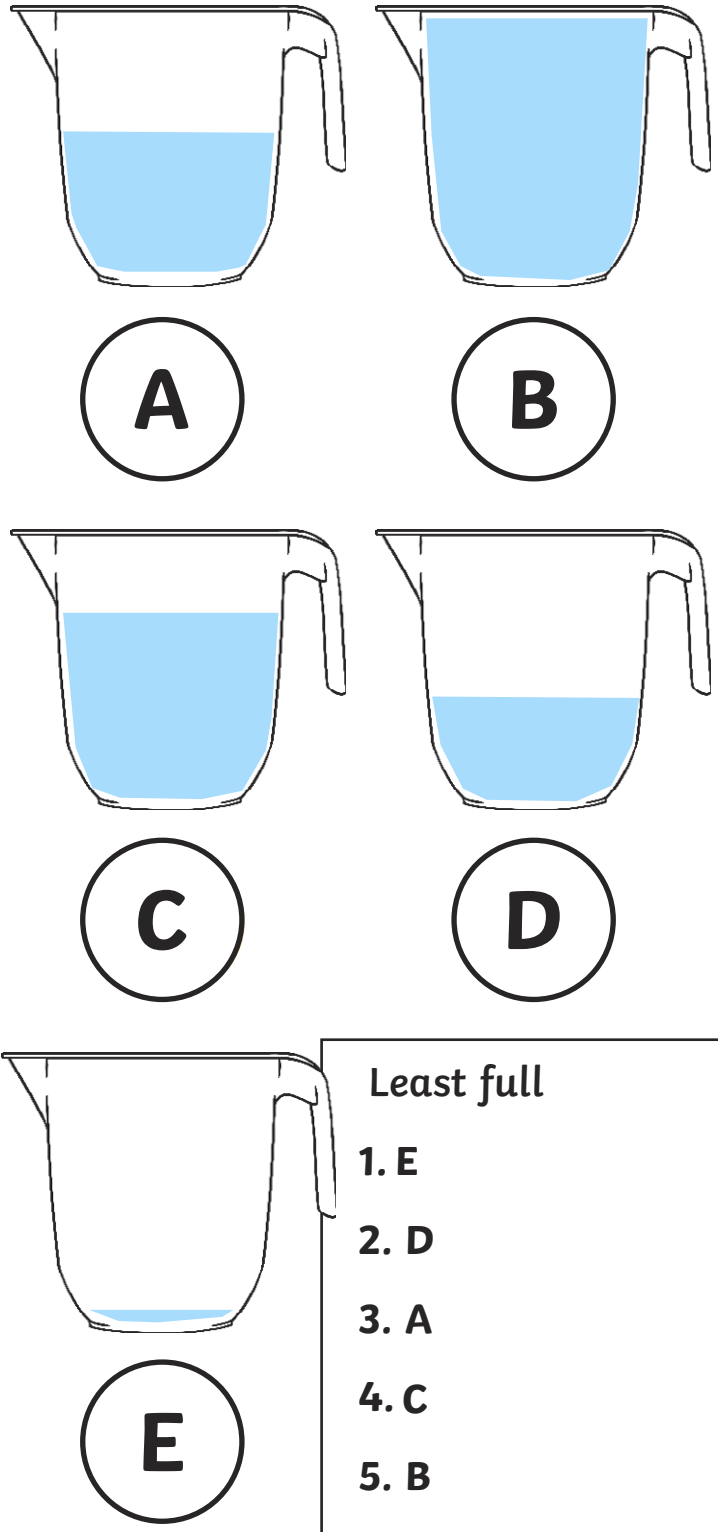

Put these jugs in order from least full to most full:

Least full

1. E
2. D
3. A
4. C
5. B

Most full

visit twinkl.com

Word Problems

Nate is doing a maths quiz. He starts the quiz at half past nine and finishes at 10 o'clock. It takes him 2 minutes to answer each question. How many questions does he answer?

Nate works for 30 minutes. If each question takes 2 minutes that means he answered 15 questions. 15 × 2 = 30

Missing Number

Fill in the missing number:

45 + 32 = **77**

52 + 37 = **89**

28 + 35 = **63**

Fill in the missing number:

57 =
50 + **7**

40 + **17**

30 + **27**

20 + 37

10 + **47**

visit twinkl.com